Corbettmaths

Ultimate GCSE Higher Revision Question Booklet

Revision Video

Answers

Contents

Adding Fractions…… 5
Multiplying Fractions…… 5
Dividing Fractions…….. 6
Reciprocals…… 6
Arithmetic with Decimals…….. 7
Fractions, Decimals, Percentages.. 8
Recurring Decimals…… 8, 9
Significant Figures…… 9
Use of a Calculator……9
Estimation…… 9
Best Buys…… 10
Currency…….. 10
Conversion Graphs…… 11
Indices…… 12
Laws of Indices…… 12
Negative Indices…… 13
Fractional Indices…… 13, 14
LCM…… 14
HCF…… 14
Product of Primes…… 15
Applying Product of Primes…… 15, 16
Product of Primes (LCM/HCF)…… 16
Standard Form…….. 17, 18
Expressing as a Percentage…… 19
Percentage of Amounts…… 19, 20
Percentage Change…….. 21
Simple Interest…….. 21
Multipliers…….. 22
Compound Interest…….. 22
Growth and Decay…… 23
Finance…… 23
Reverse Percentages…… 23
Simplifying Ratios…….. 23
Ratio 1:n …… 24
Forming Ratio…… 24
Ratios and Fractions…… 24
Sharing in a Ratio…….. 25
Ratio: One Quantity…….. 25
Given Two Ratios…….. 25
Ratios and Equations…… 26
Direct Proportion……26
Inverse Proportion…… 27
Proportion Graphs…… 27
Proportion - Time…… 27
Rounding (High/Low)…….. 28
Error Intervals…… 28
Upper/Lower Bounds…….. 28
Applying Bounds…….. 29
Surds…….. 30, 31
Rationalising Denominators…… 31
Product Rule for Counting…….. 32
Angles in Polygons…….. 33
Angles - Parallel Lines…… 34
Bearings…… 34, 35
Back Bearings…… 35
Constructions……36
Loci…….. 37
Views and Elevations…… 38
Speed, Distance, Time…… 39
Distance-Time Graphs…… 40
Density…… 41
Pressure…… 41
Population Density…… 42
Parts of a Circle…… 42
Circumference…….. 43
Perimeter of a Semi-Circle…… 43
Arc Length…… 43
Area of a Trapezium…… 44
Area of Compound Shapes…… 44
Area of a Circle…… 45
Area of a Semi-Circle…….. 45
Area of a Sector…… 46
Volume of a Prism…… 46
Volume of a Cylinder…… 47
In terms of Pi…… 47
Volume of a Cone…… 48
Volume of a Pyramid…… 48
Volume of a Sphere…….. 49

Volume of a Frustum..... 49
Composite Solids..... 50
Surface Area..... 50
Surface Area of a Cylinder..... 51
Surface Area of a Cone..... 51
Surface Area of a Sphere..... 52
Units (Area/Volume)..... 52
Imperial Units..... 52
Pythagoras..... 53
Trigonometry..... 54
Exact Trig Values..... 55
3D Trigonometry..... 55
3D Pythagoras..... 56
Sine Rule..... 57
Ambiguous Case..... 58
Cosine Rule..... 58, 59
Area of a Triangle..... 59
Area of a Segment..... 60
Translations..... 60
Rotations..... 61
Reflections..... 61
Enlargements..... 62
Negative Scale Factors..... 62
Invariant Points..... 63
Similar Shapes..... 63
Congruent Triangles..... 64
Similar Shapes (Area/Volume)..... 64, 65
Circle Theorems..... 65 - 67
Geometric Proof..... 68
Column Vectors..... 68
Vectors..... 69
Collecting Like Terms..... 70
Substitution..... 70
Laws of Indices..... 71
Expanding a Single Bracket..... 71
Expanding Two Brackets..... 72
Expanding Three Brackets..... 72
Factorisation..... 72
Factorising Quadratics..... 73
Difference Between 2 Squares..... 74
Linear Equations..... 74
Forming Equations..... 74
Solving Quadratics..... 75
Quadratic Equations..... 75
Quadratic Formula..... 76
Completing the Square..... 77
Changing the Subject..... 77, 78
Algebraic Fractions..... 78 - 80
Identities..... 80
Drawing Linear Graphs..... 81
Midpoint of a Line..... 82
Coordinates and Ratio..... 82
Length of a Line..... 83
Gradient..... 83
Equation of a Line..... 84, 85
Parallel Lines..... 86
Perpendicular Lines..... 86
Real-Life Graphs..... 87
Simultaneous Equations..... 87, 88
Graphical Solutions..... 89
Non-Linear Simultaneous Eqns..... 90
Equation of a Circle..... 90
Equation of a Tangent..... 91
Rates of Change..... 92
Area under a Graph..... 93
Composite Functions..... 94
Inverse Functions..... 95
Drawing Quadratic Graphs..... 96
Solving Quadratics Graphically..... 97
Sketching Quadratics..... 97
Intersection Points..... 97
Quadratics - Graphical Solutions..... 98
Quadratics: Completing the Square.... 99
Reciprocal Graphs..... 100
Cubic Graphs..... 101
Exponential Graphs..... 102
Transforming Graphs..... 103
Iteration..... 104
Trig Graphs..... 105
Solving Inequalities..... 105

Inequalities on a Number Line…….. 106
Graphical Inequalities……. 107
Quadratic Inequalities……. 108
Triangular Numbers……. 109
Fibonacci…….. 109
nth Term…… 109, 110
Arithmetic Progressions…… 110
Geometric Progressions…… 110
Quadratic nth Term…… 111
Algebraic Proof…….. 111
Frequency Trees…… 111
Two-Way Tables……. 112
Composite Bar Charts…….. 112
Pie Charts…… 113
Scatter Graphs…… 114
Frequency Polygons…….. 115
Mode from Frequency Tables…….. 115
Mean from Frequency Tables…… 116
Median from Frequency Tables……. 116
Combined Mean…….. 117
Estimated Mean…….. 117
Modal Class…….. 118
Class containing the Median……. 118
Median from Grouped Data…….. 119
Stem and Leaf……. 119
Quartiles…… 120
Cumulative Frequency……. 121 - 123
Box Plots…….. 123
Histograms…… 124 - 126
Probability……. 127
Not Happening……. 127
Expectation…….. 127
Relative Frequency…….. 128
Tree Diagrams…….. 129
Independent Events……. 130
Conditional Probability…….130
Venn Diagrams…….. 131, 132
Capture Recapture……133
Samples…… 133

Adding & Subtracting Fractions - Video 133

1. Work out $\frac{5}{8} + \frac{1}{3}$

……

2. Work out $\frac{7}{15} - \frac{3}{10}$

……

3. Work out $5\frac{1}{4} + 1\frac{2}{5}$

……

Multiplying Fractions - Video 142

4. Work out $\frac{1}{2} \times \frac{2}{3}$

……

5. Work out $\frac{3}{8} \times 1\frac{2}{5}$

……

Dividing Fractions - Video 134

6. Work out $\frac{3}{4} \div \frac{9}{10}$

……

Reciprocals - Video 145

7. Write down the reciprocal of 20

……

8. Write down the reciprocal of $\frac{1}{5}$

……

9. Write down the reciprocal of $\frac{3}{8}$

……

10. Write down the reciprocal of $7\frac{1}{2}$

……

Arithmetic with Decimals - Videos 90, 91, 92, 93, 94

11. Work out 6.15 + 2.497

……

12. Work out 7.3 – 2.542

……

13. Work out 0.9 x 0.012

……

14. Work out 74.58 ÷ 5

……

15. Work out 14.6 ÷ 0.02

……

Fractions, Decimals and Percentages - Videos 129, 130

16. Fill in the missing values

Fraction	Decimal	Percentage
$\frac{13}{40}$		
	0.085	
		280%
$\frac{2}{30}$		

Recurring Decimals - Video 96a

17. Circle the two fractions below that are recurring when converted to decimals.

$\frac{4}{5}$ $\frac{2}{3}$ $\frac{1}{10}$ $\frac{7}{9}$ $\frac{3}{8}$

Recurring Decimals - Video 96

18. Use algebra to write $0.\dot{3}\dot{8}$ as a fraction.

.....

19. Use algebra to write $0.12\dot{7}$ as a fraction.

.....

Rounding - Video 279a

20. Round 294720 to 3 significant figures

.....

21. Round 0.45218 to 2 significant figures

.....

Use of a Calculator - Video 352

22. Calculate the value of $\dfrac{5}{0.8^3 - cos(27^\circ)}$

.....

Estimation - Video 215

23. Estimate the value of $\dfrac{49.1 \times 40.4}{9.05 - 5.1}$

.....

Best Buys - Video 210

24. A shop sells the same type of highlighter in two different packs.
Pack A has 6 highlighters and costs £3.50
Pack B has 9 highlighters and costs £5.30

Which pack is better value for money?

……

Exchange Rates - Video 214a

25. Orla went to Spain.
She changed £425 into euros (€).

The exchange rate was £1 = €1.16

Change £425 into euros.

€……

26. On her return to Belfast, Orla changed €80 into pounds (£).

The new exchange rate was £1 = €1.25

Change €80 into pounds.

£……

Conversion Graphs - Videos 151, 152

27.

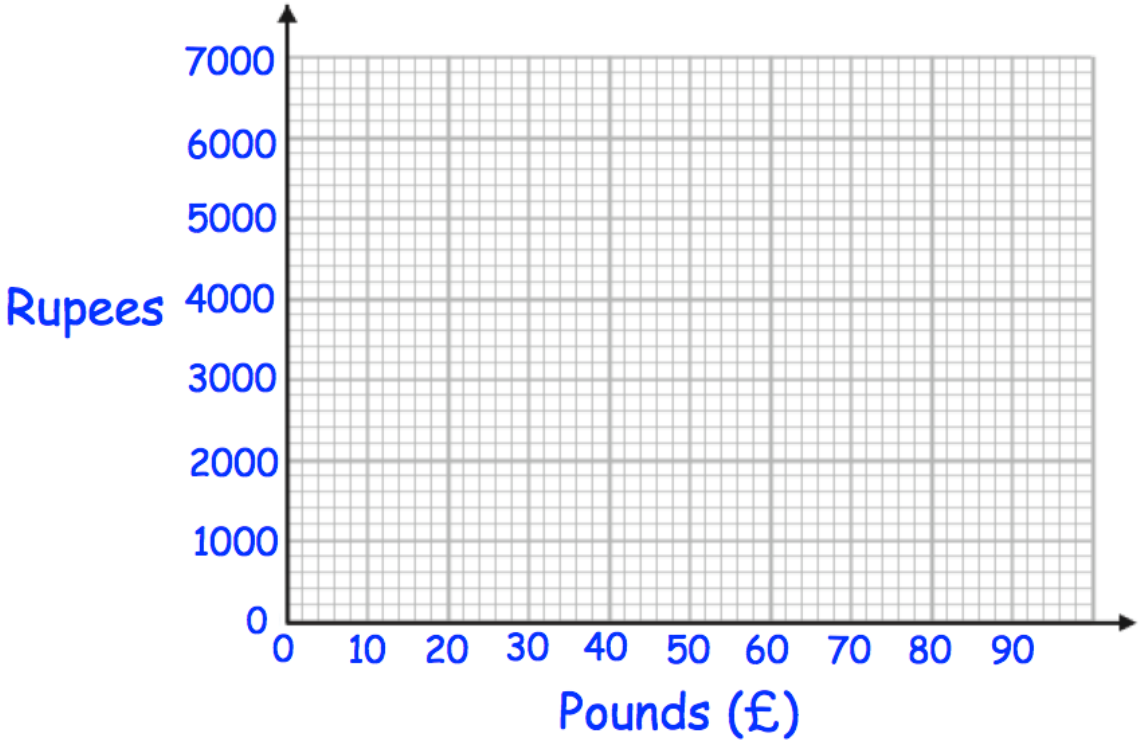

Complete the table below

Pounds	0	1	10	50
Rupees	0	90		

Draw a conversion graph for converting between pounds and rupees.

Indices - Video 172

28. Work out 2^4

……

29. Calculate 9^4

……

30. Write 6 x 6 x 6 x 6 x 6 in index form

……

Laws of Indices - Video 174

31. Write $2^3 \times 2^5$ in the form 2^n

……

32. Write $5^{10} \div 5^2$ as a single power of 5

……

33. Write $(10^6)^2$ in the form 10^n

……

Negative Indices - Video 175

34. Work out 5^{-2}

……

35. Work out 10^{-3}

……

36. Work out $\left(\frac{2}{3}\right)^{-2}$

……

Fractional Indices - Video 173

37. Work out $9^{\frac{1}{2}}$

……

38. Work out $1000^{-\frac{1}{3}}$

……

39. Work out $27^{\frac{2}{3}}$

……

40. Work out $32^{-\frac{3}{5}}$

……

LCM/HCF - Videos 218, 219

41. Find the lowest common multiple of 12 and 15

……

42. Find the highest common factor of 18 and 45

……

Product of Primes - Video 223

43. Write 20 as a product of primes.
Give your answer in index form.

……

44. Write 48 as a product of primes.
Give your answer in index form.

……

45. When a number is written as a product of primes, the answer is $2^2 \times 3^2 \times 5$
What was the number?

……

Applying Product of Primes - Video 223a

46. A number, y, written as a product of primes is 5×7^2
Write the number 14y as a product of primes.

……

47. Given that $120 = 2^3 \times 3 \times 5$

Find the lowest whole number that 120 would need to be multiplied by to give a cube number.

……

Product of Primes - LCM/HCF - Video 224

48. Find the HCF and LCM of 48 and 60

HCF = ……

LCM = ……

Standard Form - Videos 300, 301, 302, 303

49. Write 700000 in standard form

……

50. Write 28000 in standard form

……

51. Write 0.094 in standard form

……

52. Write 1.7×10^4 as an ordinary number

……

53. Write 9.2×10^{-3} as an ordinary number.

……

54. Write 450×10^5 in standard form.

……

55. Work out $(3.8 \times 10^5) + (1.9 \times 10^6)$

……

56. Work out $(6 \times 10^3) \times (4 \times 10^5)$
Give your answer in standard form.

……

57. Work out $(4 \times 10^9) \div (5 \times 10^{-2})$
Give your answer in standard form.

……

Expressing as a Percentage - Video 237

58. Josie scored 19 out of 20 in a test.

    Write Josie's result as a percentage.

……%

59. There are 29 students in a class.
    6 of the students are left handed.

    What percentage of the class are left handed?
    Give your answer to 1 decimal place.

……%

Percentages of Amounts (Non-Calculator) - Video 234

60. Work out 50% of 18

……

61. Work out 10% of 350

……

62. Work out 25% of 32

……

63. Decrease 90 by 30%

……

64. Work out 175% of 60

……

Percentages of Amounts (Calculator) - Video 235

65. Work out 3% of 2800

……

66. Work out 34% of 700

……

Percentage Change - Video 233

67. Eoin bought an antique for €35
He sold the antique for €49

Work out the percentage profit

……%

68. Last year, a football team sold 800 season ticket
This year, the team sold 745 season tickets

Calculate the percentage decrease.

……%

Simple Interest - Video 236a

69. Niamh invests £500 for 2 years at 3% simple interest.
Work out how much interest Niamh earns at the end of the 2 years.

£……

Multipliers - Video 239

70. Increase 120 by 10%

……

71. Decrease 60 by 25%

……

Compound Interest - Video 236

72. Fiona leaves £1600 in the bank for three years.
It earns compound interest of 4% each year.

Calculate the total amount Fiona has in the bank at the end of the three years.

£……

Growth and Decay/Finance - Video 236

73. The value of a motorcycle was £14000 on 1st April 2020.
Every three months the value of the motorcycle decreases by 2% of its value at the start of that three months.

What was the value of the motorcycle on 1st April 2022?

£……

Reverse Percentages - Video 240

74. The price of a chair is reduced by 20% in a sale.
The sale price of the chair is £20.80

What is the normal price of the chair?

£……

75. A limited edition bag of sugar contains 35% more than a standard bag.
The limited edition bag contains 702g of sugar.

How much sugar is in the standard bag?

……g

Simplifying Ratio - Video 269

76. Simplify the ratio 84 : 126

……

Ratio: 1:n or n:1 - Video 271c

There are 180 red pens and 40 black pens in a box.

77. Write down the ratio of red pens to black pens in the box.
Give your answer in the form n : 1

……

Forming Ratio - Video 271c

In a bag, there are red, yellow and blue sweets.
There are twice as many red sweets as yellow sweets.
There are three times as many blue sweets as red sweets.

78. Write down the ratio of the number of red sweets : yellow sweets : blue sweets

……

Ratio & Fractions - Video 269a

The ratio of red to white counters in a bag is 3:5

79. What fraction of the counters are red?

……

80. What percentage of the counters are white?

……

81. Mark says that there are 72 counters in the bag.
Could Mark be correct?

……

Sharing in a Ratio - Video 270

82. The ratio of adults to children on a flight is 17:3
There are 160 people altogether on the flight.

How many children are on the flight?

……

Given One Quantity - Video 271

83. The ratio of the size of angle A to angle B is 4:9
Angle B is 72°

Find the size of angle A.

……°

Given Two Ratios - Video 271a

84. Given that a : b = 2 : 3 and b : c = 5 : 1

Find a : b : c

……

Ratios and Equations - Video 271a

85. $y : x = 5 : 1$

    Write an equation linking x and y.

    .....

86. $x : y = 2 : 5$

    Write an equation linking x and y.

    .....

87. $y = 3x$

    Write the ratio $x : y$

    .....

Direct Proportion - Video 254

H is directly proportional to the cube of c.
When H = 40, c = 2.

88. Express H in terms of c.

    .....

89. Find the value of H when c = 5

    .....

Inverse Proportion - Video 255

q is inversely proportional to the square of t.
When q = 7.5, t = 1.6

90. Calculate the value of q when t = 8

……

91. Calculate the value of t when q = 1.875

……

Proportion Graphs - Video 254

92.

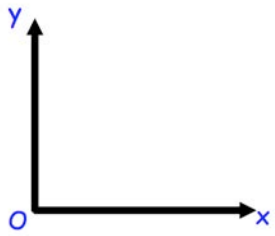

Sketch the graph of y is directly proportional to x^2.

Proportion: Time - Video 255c

It takes 5 builders, 8 days to build a wall.

93. How long would it take 2 builders?

……

94. State an assumption that you have made in working out your answer.

……

Rounding (Highest/Lowest) - Video 280

There are 6300 jelly beans in a jar to the nearest hundred.

95. Write down the lowest possible number of jelly beans in the jar.

……

96. Write down the greatest possible number of jelly beans in the jar.

……

Error Intervals - Video 377

97. Jessica rounds a number, y, to the nearest hundred.
Her result is 2800.

Write down the error interval for y.

……

Upper/Lower Bounds - Video 183

98. A rectangular rugby pitch has a width of 74m, measured to the nearest metre.
The length of the pitch is 115m, measured to the nearest 5 metres.

Calculate the upper bound for the perimeter.

……m

Applying Bounds - Video 184

99. Felix has 8kg of sugar, correct to the nearest 100g.
Each cake he makes use 300g of sugar, correct to the nearest 10g.

What is the minimum amount of sugar that Felix could have left after making 6 cakes?

……g

100. Sophie estimated that the distance between Glengormley and Newcastle is about 40 miles and that her average driving speed would be 60 mph.

She estimated the distance to the nearest 10 miles and the speed to the nearest 10 mph.

Calculate the upper bound of the time the journey should take.
Give your answer to the nearest minute.

……minutes

Surds - Videos 305, 306, 307, 308

101. Work out $\sqrt{10} \times \sqrt{3}$

……

102. Work out $\sqrt{5} \times \sqrt{20}$

……

103. Work out $2\sqrt{3} \times 3\sqrt{5}$

……

104. Work out $(\sqrt{5})^4$

……

105. Work out $\dfrac{\sqrt{12}}{\sqrt{3}}$

……

106. Simplify $\sqrt{63}$

.....

107. Work out $\sqrt{90} + \sqrt{1000}$

.....

108. Expand and simplify $(2 + \sqrt{3})(4 - \sqrt{3})$

.....

Rationalising Denominators - Video 307

109. Rationalise the denominator $\dfrac{2}{\sqrt{3}}$

.....

110. Rationalise the denominator $\dfrac{4 + \sqrt{5}}{3 - \sqrt{2}}$

.....

Product Rule for Counting - Video 383

At Corbett's Cafe there are

7 starters
16 main dishes
11 desserts

A meal voucher allows a customer to pick one starter, one main dish and one dessert for £10

111. How many different ways are there to choose a meal?

……

Three of the starters and four of the main dishes contain fish.
A different customer uses their meal voucher but they do not like fish.

112. How many different meal combinations can they choose?

……

Angles (polygons) - Video 32

113.

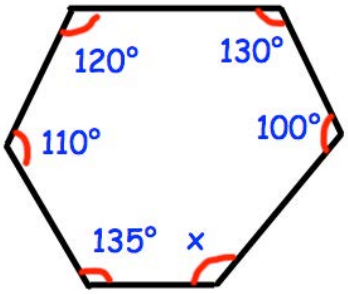

Find the size of angle x.

……°

114. Work out the sum of the interior angles for 18 sided polygon.

……°

115. The sum of the interior angles in a polygon is 3960°
Work out the number of sides the polygon has.

…… sides

116. Calculate the size of each interior angle in a regular polygon with 40 sides.

……°

117. Calculate the size of each exterior angle in a regular polygon with 45 sides.

……°

Angles in Parallel Lines - Video 25

118.

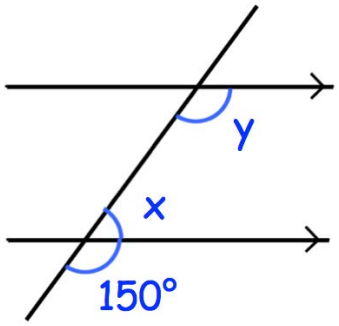

Find the sizes of angles x and y.

x = ……° y = ……°

Bearings - Video 26

119. Write down the three figure bearing of Newry from Armagh

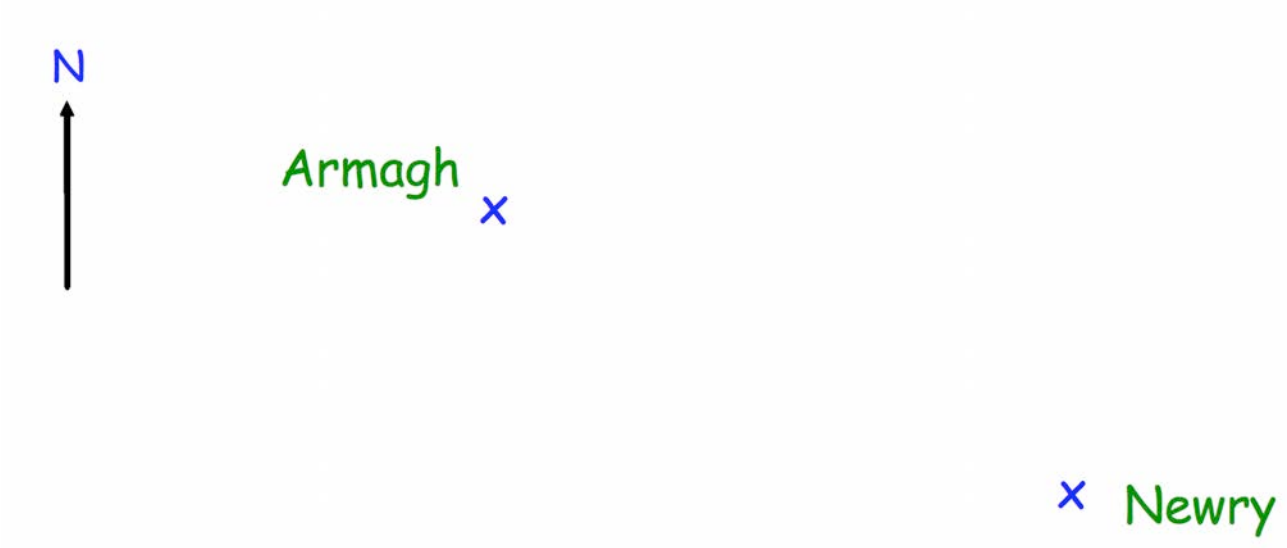

……°

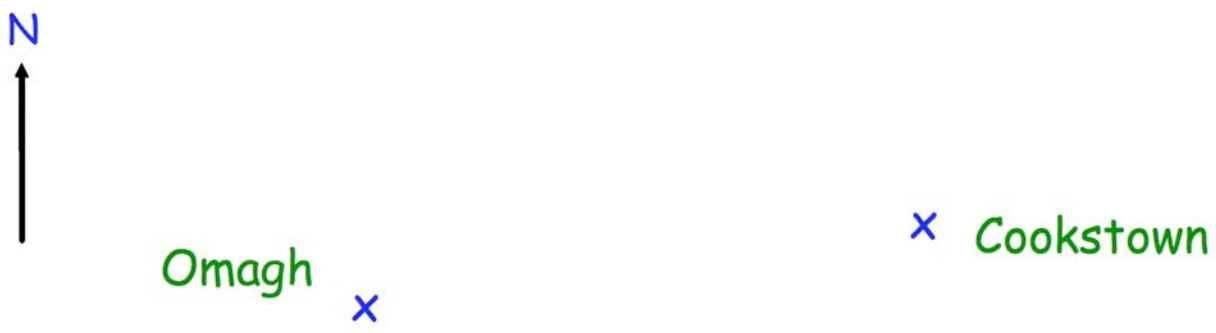

120. Write down the three figure bearing of Omagh from Cookstown

……°

Back Bearings - Video 27a

121. The bearing of town A from town B is 140°
What is the bearing of town B from town A?

……°

Constructions - Videos 78, 72, 79

122.

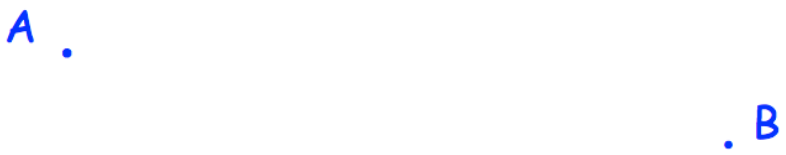

Use ruler and compasses to construct the perpendicular bisector of AB.
You must show clearly all your construction arcs.

Loci - Videos 75 to 77

123.

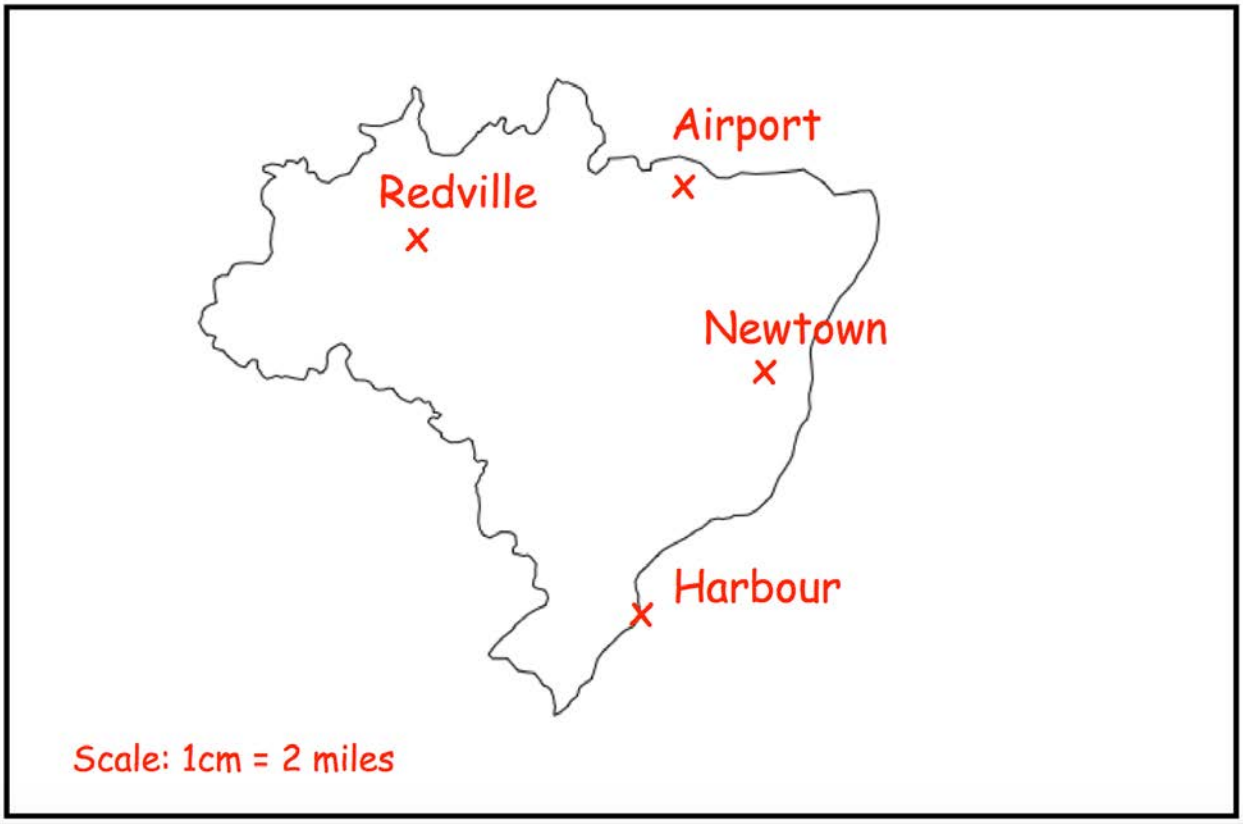

A farm is closer to Newtown than to Redville.
It is less 6 miles away from the Airport.

Shade the region on the map where the farm could be.

Views and Elevations - Video 354

124. Shown below is a solid shape made from 6 centimetre cubes.

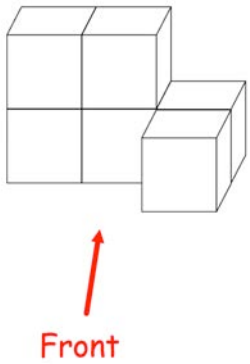

On the centimetre square grid, draw the front elevation.

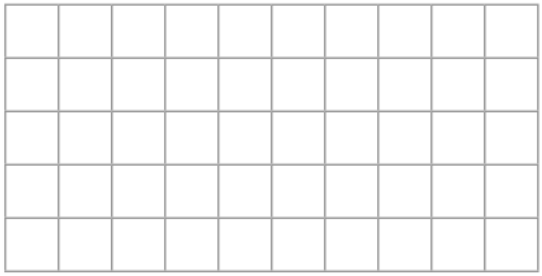

On the centimetre square grid, draw the plan view.

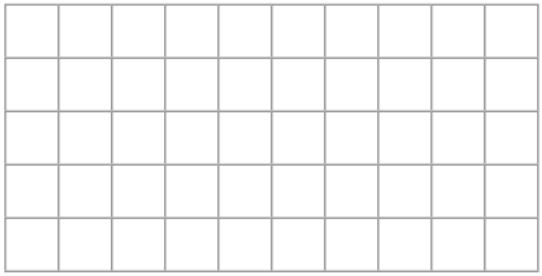

Speed, Distance, Time - Video 299

125. A car travels 300 miles in 5 hours 40 minutes.
Work out the average speed of the car.
Give your answer to 1 decimal place.

……mph

126. Richard runs at a speed of 8m/s for 25 seconds.
How far does Richard run?

……m

127. Paige drives 90 miles at a speed of 60mph.
How long does the journey take?

……

Distance-Time Graphs - Video 171

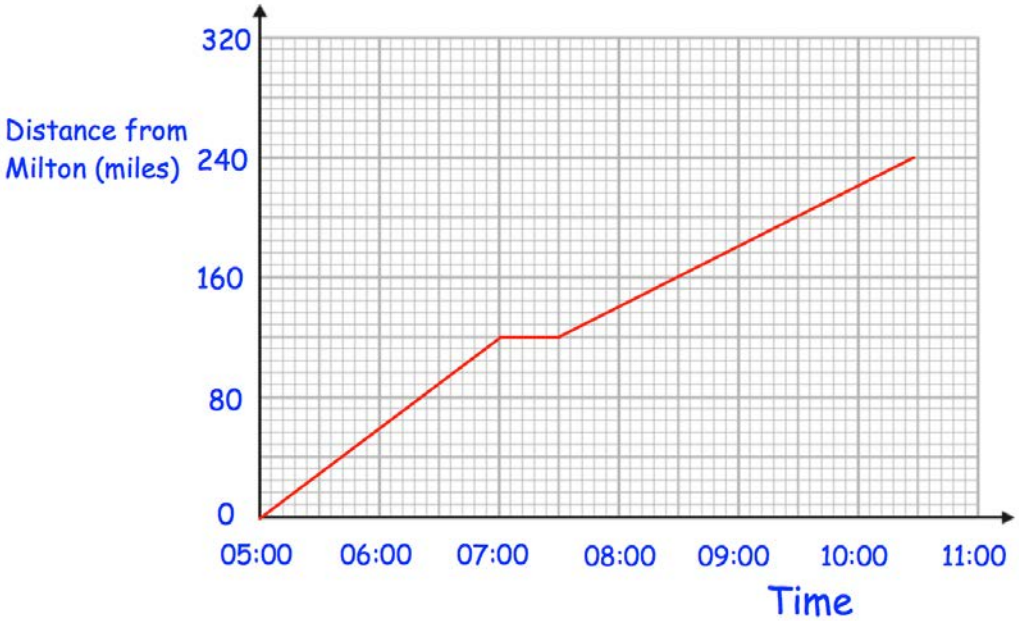

A train travels from Milton to Redville, stops for 30 minutes and then travels to Leek.

128. How far is Redville from Milton?

……miles

129. How long did it take the train to travel from Redville to Leek?

……

130. Work out the average speed of the train for the journey from Milton to Redville

……mph

Density - Video 384

131. A piece of aluminium has a mass of 575.4g and a volume of 210cm^3

Calculate the density of the aluminium

……g/cm^3

132. A statue has a volume of 120cm^3 and is made from zinc with a density of 7.14g/cm^3

Calculate the mass of the statue

……g

Pressure - Video 385

133. A cube with side length 8cm is placed on a table.
The cube exerts a force of 400N on the table.

Work out the pressure on the table in Newtons/cm^2

……N/cm^2

Population Density - Video 384a

134. A town has a population density of 184 per km^2
The town covers an area of $72km^2$

Work out the population of the town.

.....

Parts of a Circle - Video 61

135.

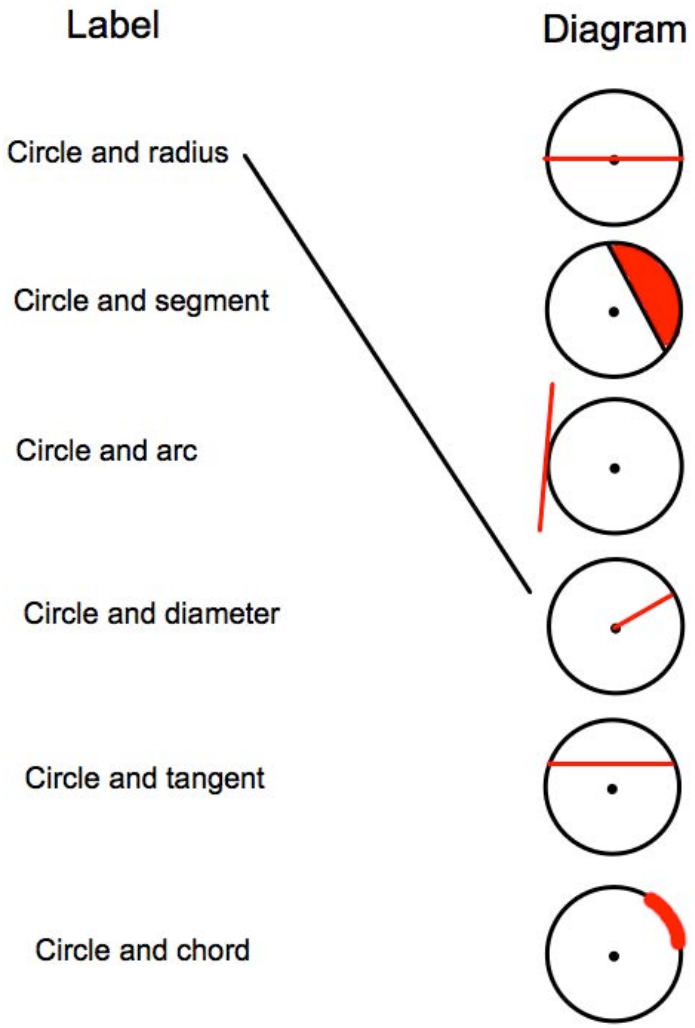

Circumference - Video 60

136.

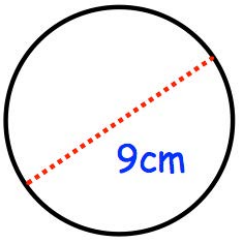

Calculate the circumference of this circle.
Give your answer to 1 decimal place.

……cm

Perimeter of a Semi-Circle - Video 243

137.

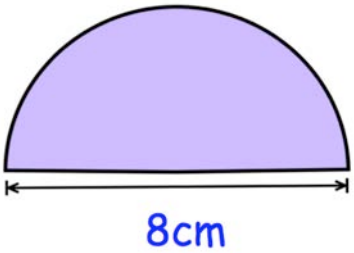

Calculate the perimeter of this semi-circle

……cm

Arc Length - Video 58

138.

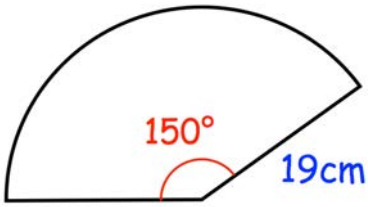

Find the perimeter of this sector.
Give your answer to 1 decimal place.

……cm

Area of a Trapezium - Video 48

139.

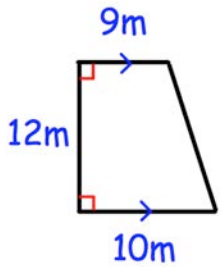

Calculate the area of the trapezium

……m^2

Area of Compound Shapes - Video 41

140.

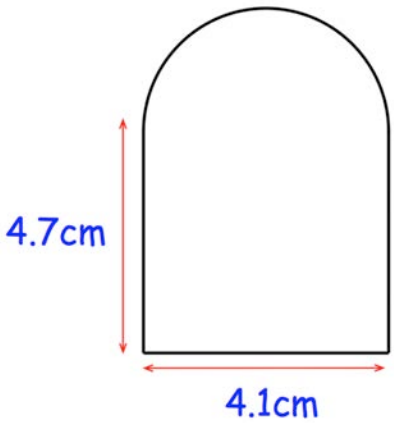

Calculate the area of this compound shape.

……cm^2

Area of a Circle - Video 59

141.

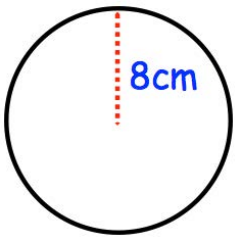

Calculate the area of this circle.
Give your answer to 1 decimal place.

……cm^2

Area of a Semi-Circle - Video 47

142.

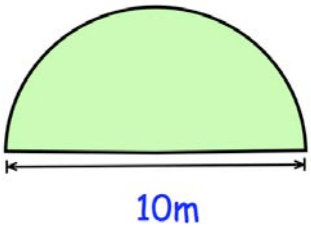

Calculate the area of this semi-circle

……m^2

Area of a Sector - Video 46

143.

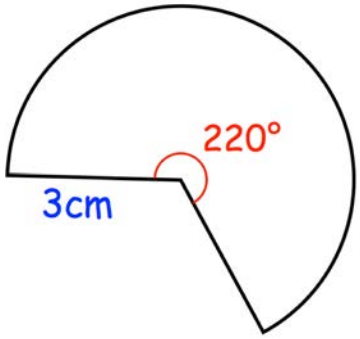

Find the area of this sector.
Give your answer to 1 decimal place.

……cm^2

Volume of a Prism - Video 356

144.

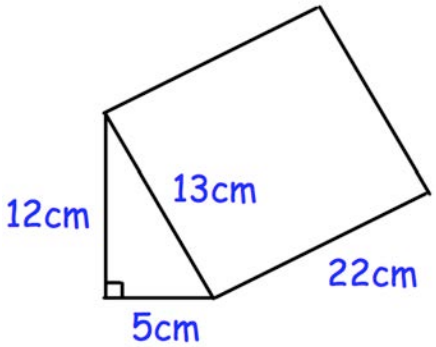

Calculate the volume of the triangular prism.

……cm^3

Volume of a Cylinder - Video 357

145.

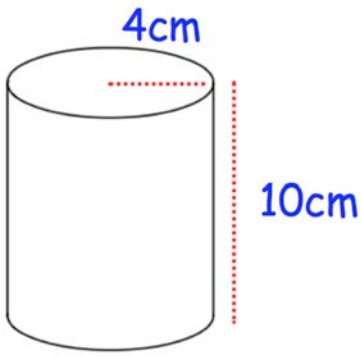

Calculate the volume of the cylinder.

……cm ^{3}

In terms of Pi - Video x

146.

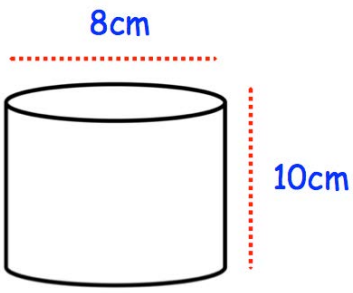

Calculate the volume of the cylinder.
Give your answer in terms of π

……cm ^{3}

Volume of a Cone - Video 359

147.

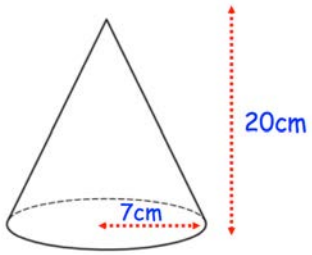

Calculate the volume of the cone.
Give your answer to 1 decimal place.

……cm³

Volume of a Pyramid - Video 360

148.

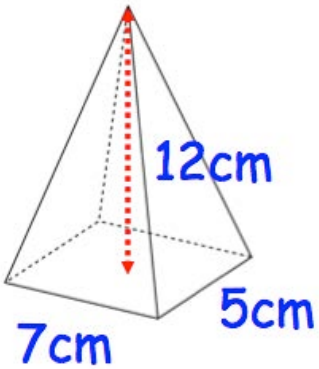

Work out the volume of the pyramid.

……cm³

Volume of a Sphere - Video 361

149.

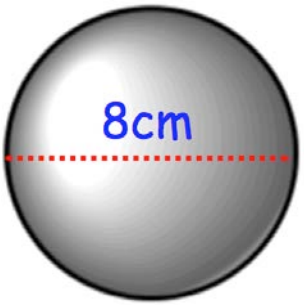

Calculate the volume of the sphere.
Give your answer to 1 decimal place.

……cm^3

Volume of a Frustum - Video 360a

150.

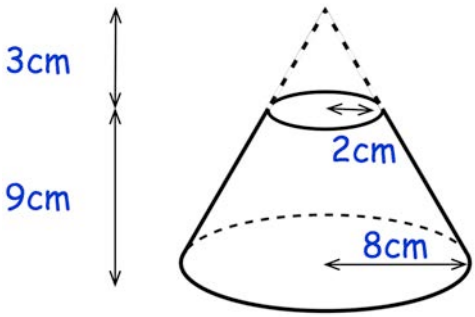

Find the volume of the frustum below.

……cm^3

Composite Solids - Video 360

151.

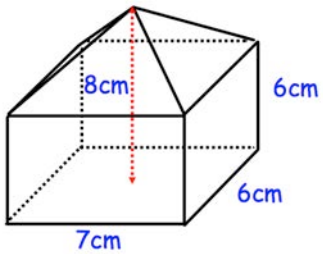

A solid glass paperweight is shown below.
The density of the glass used is 2.5g/cm^3
Work out the mass of the paperweight.

……g

Surface Area - Video 310

152.

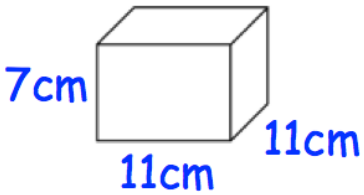

Work out the surface area of this cuboid.

……cm^2

Surface Area of a Cylinder - Video 315

153.

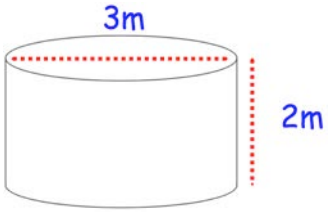

Calculate the surface area of the cylinder.
Give your answer to 2 decimal places.

……cm²

Surface Area of a Cone - Video 314

154.

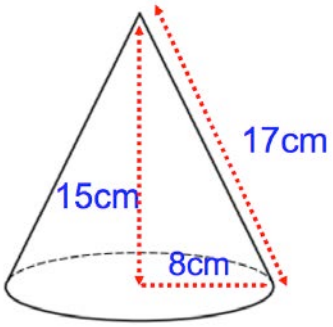

Calculate the surface area of the cone.
Give your answer to 1 decimal place.

……cm²

Surface Area of a Sphere - Video 313

155.

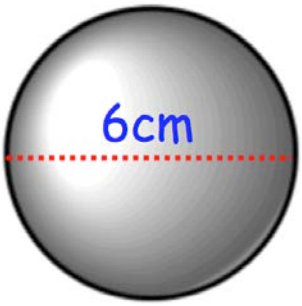

Calculate the surface area of the sphere.
Give your answer to 1 decimal place.

……cm^2

Converting Units for Area/Volume - Videos 350, 351

156. Write $7m^2$ in cm^2

……cm^2

157. Write $19000000cm^3$ in m^3

……m^3

Imperial Units - Videos 349a, 349b, 349c

158. Given that 5 miles = 8 kilometres, convert 25 miles in kilometres

……km

Pythagoras - Video 257

159.

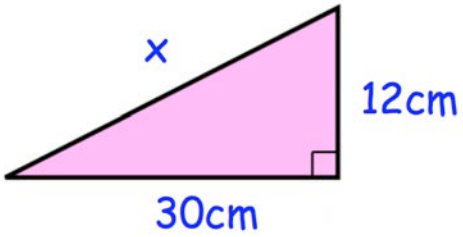

Find x.
Give your answer to 2 decimal places.

……cm

160.

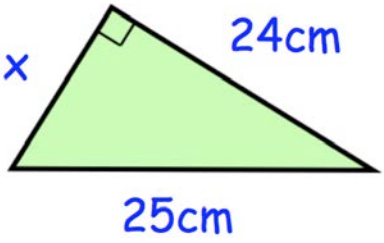

Find x.
Give your answer to 2 decimal places.

……cm

Trigonometry - Videos 329, 330, 331

161.

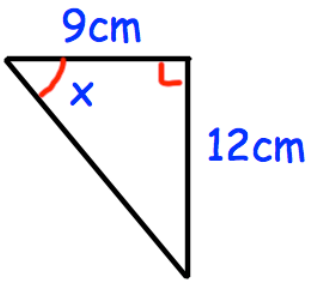

Find x

……°

162.

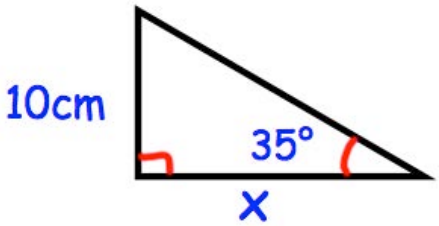

Find x

……cm

163.

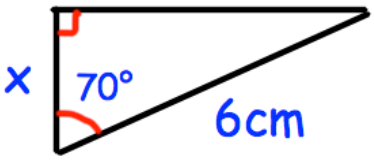

Find x

……cm

Exact Trig Values - Videos 329, 330, 331

164. Write down the value of cos90°

……

3D Trigonometry - Video 332

165.

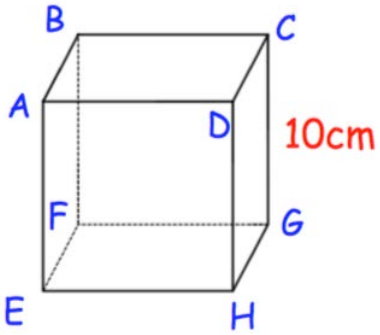

Shown below is cube ABCDEFGH.
Work out the size of angle CEG

……°

3D Pythagoras - Video 259

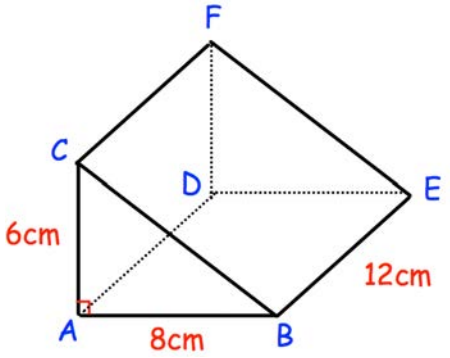

166. Work out the length of BC

……cm

167. Work out the length of BF

……cm

Sine Rule - Videos 333, 334

168.

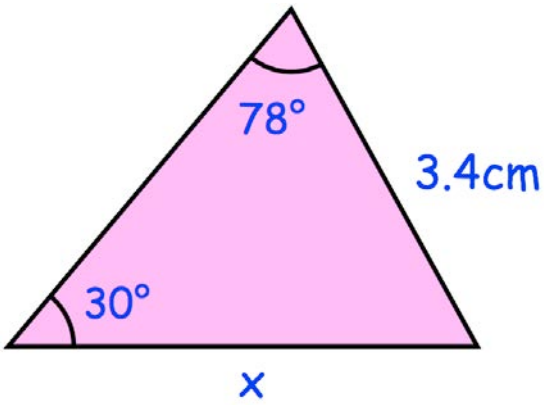

Find the size of x.

……cm

169.

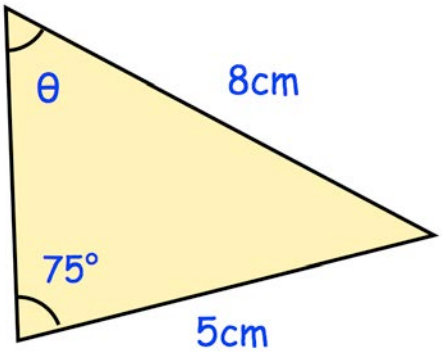

Find the size of θ.

……°

Ambiguous Case - Videos 333, 334

170.

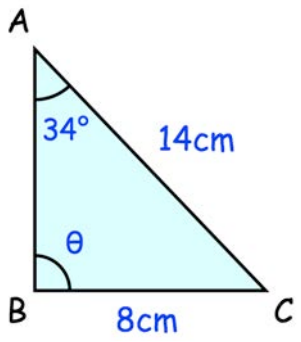

The triangle below has two possible value of θ
Find the size of these possible angles.
Give your answers to 1 decimal place.

……° and ……°

Cosine Rule - Videos 335, 336

171.

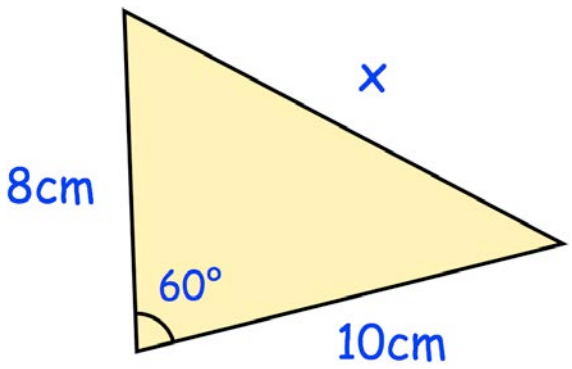

Find the size of x.

……cm

172.

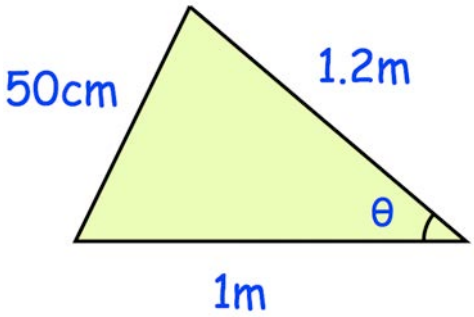

Find the size of θ.

……°

Area of any Triangle - Video 337

173.

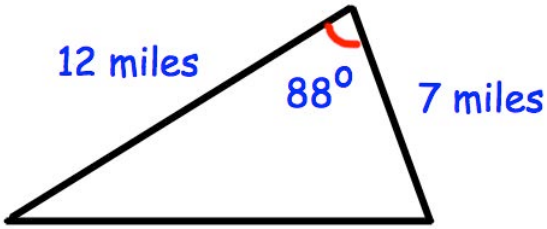

Calculate the area of the triangle below.

……square miles

Area of a Segment - Video 337

174.

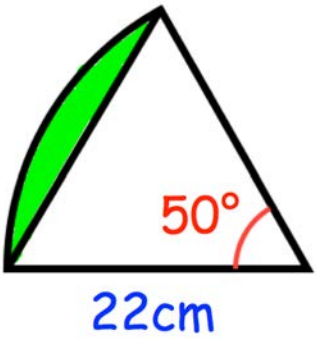

Calculate the area of the segment below.

……cm²

Translations - Video 325

175.

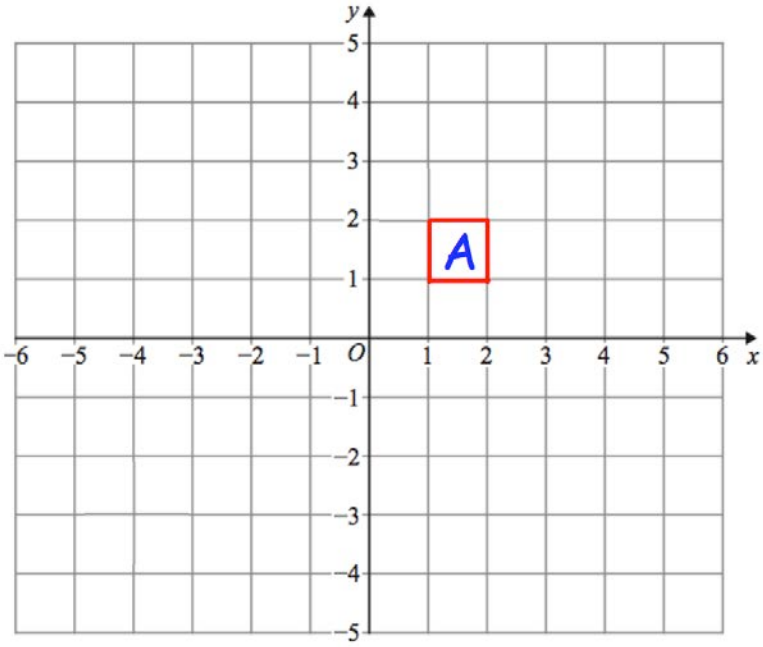

Translate A by $\begin{pmatrix} 2 \\ -3 \end{pmatrix}$

Rotations - Video 275

176.

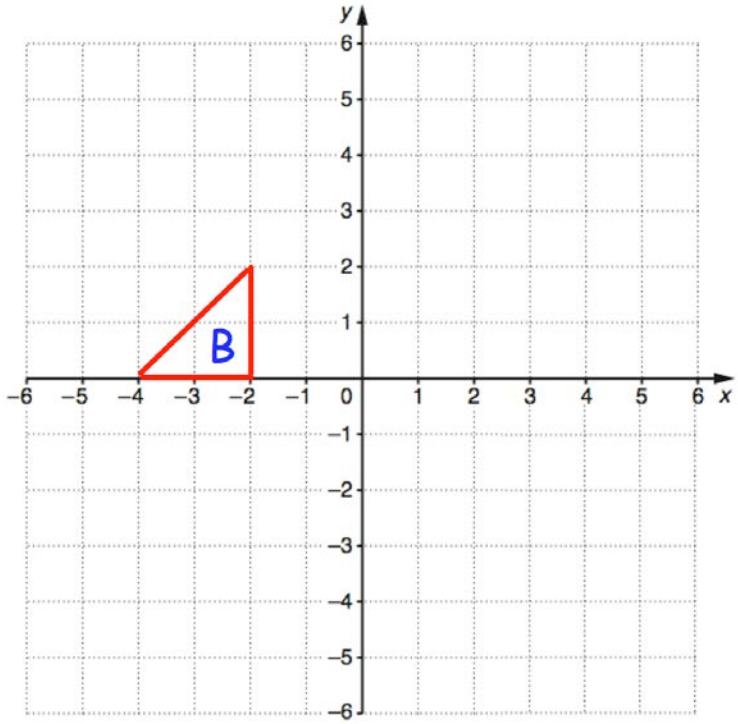

rotate 90° clockwise about (-1, -2)

Reflections - Video 272

177.

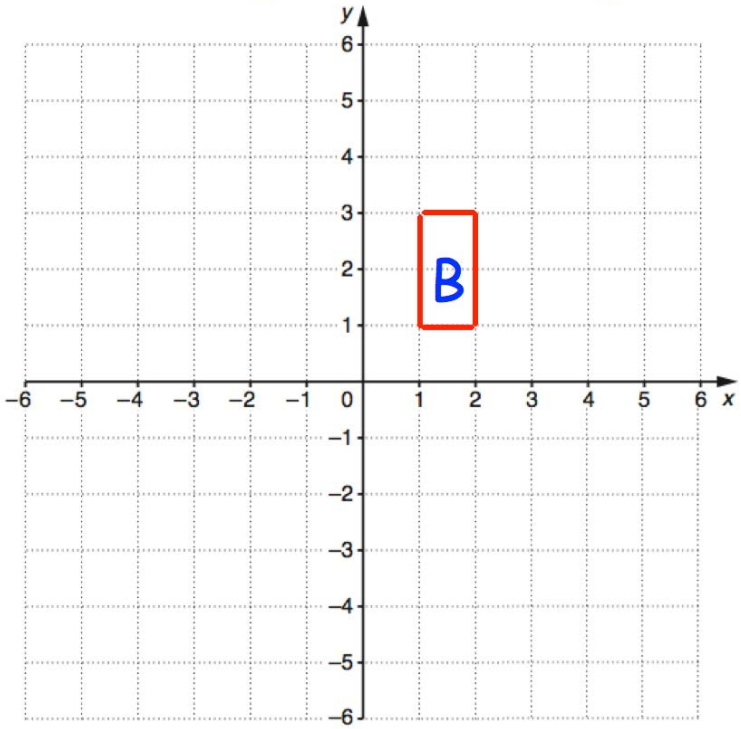

Reflect shape B in the line y = -x

Enlargements - Videos 104, 104a

178.

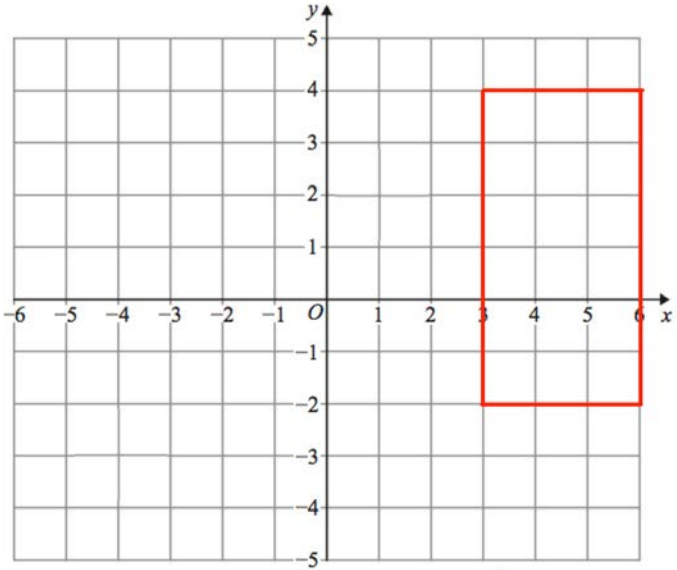

Enlarge by scale factor $\frac{1}{3}$ using (-3, 1) as the centre of enlargement

---

Negative Scale Factors - Video 108

179.

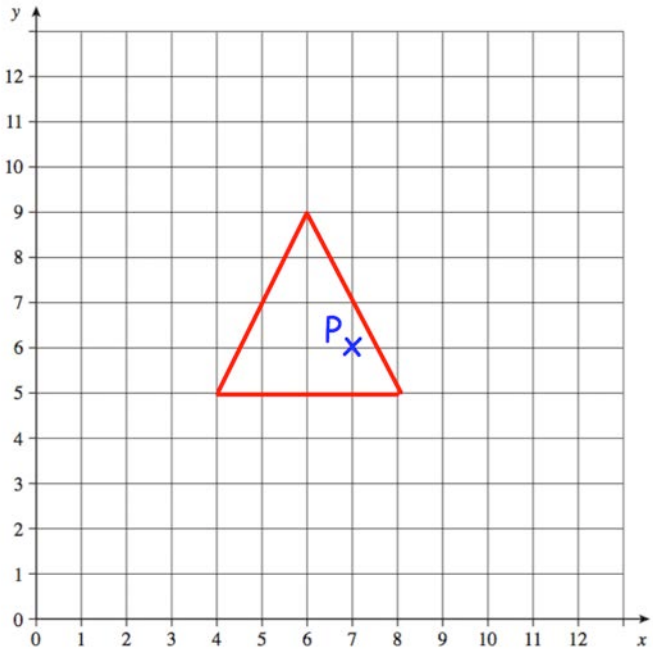

Enlarge by scale factor -2

Invariant Points - Video 392

180.

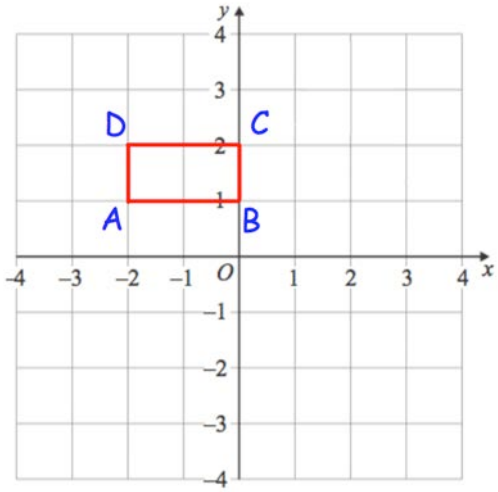

ABCD is enlarged by scale factor 2, with centre of enlargement (–2, 2)

Which vertex is invariant?

……

Similar Shapes - Video 292

181.

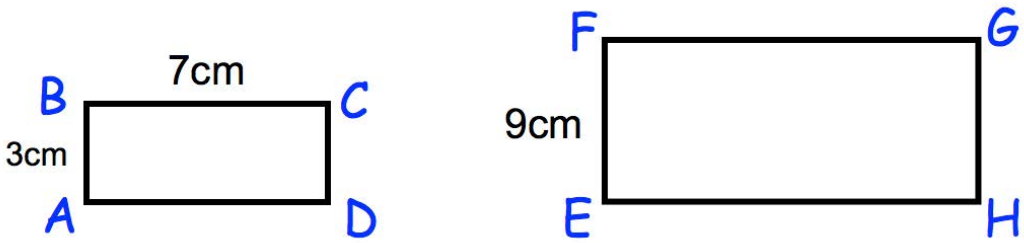

Shown below are two mathematically similar rectangles

Not drawn accurately

. Find the length of FG

……cm

Congruent Triangles - Video 67

182.

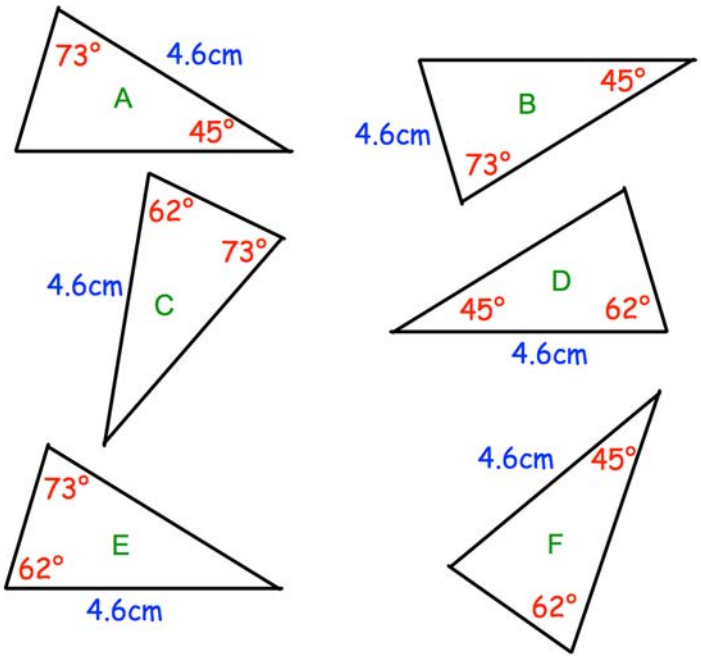

Shown are six triangles.
Which triangles are congruent?

……

Similar Shapes - Video 293b

183.

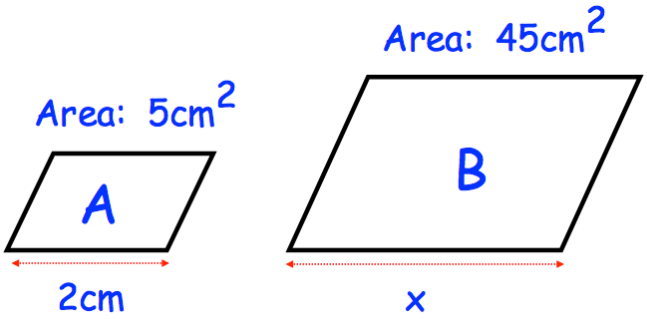

Shown below are two mathematically similar parallelograms.

Find x

……cm

184.

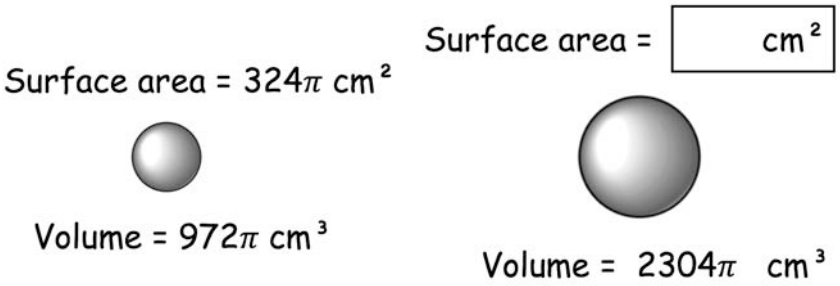

Find the surface area of the larger sphere.

……cm²

Circle Theorems - Videos 64, 65

185.

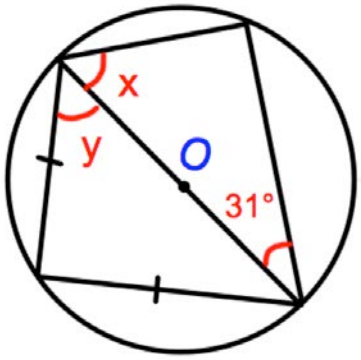

Find x and y

x = ……°

y = ……°

186.

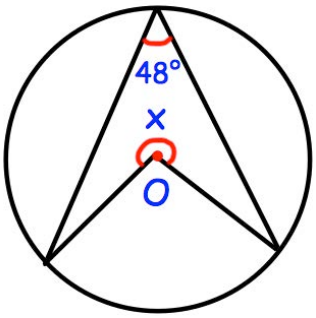

Find x

x = ……°

187.

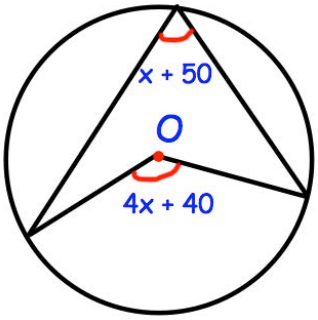

Find x

x = ……°

188.

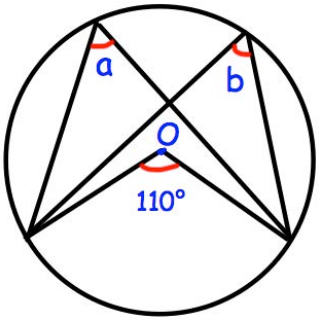

Find a and b

a = ……°

b = ……°

189.

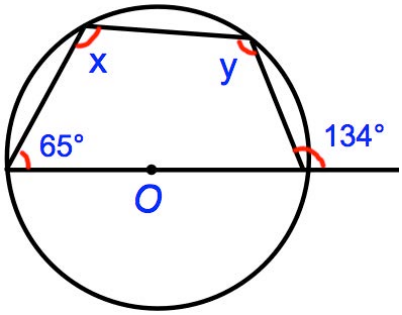

Find x and y

x = ……°

y = ……°

190.

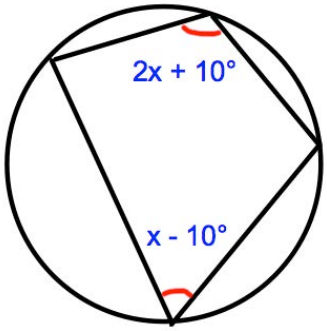

Find x

x = ……°

191.

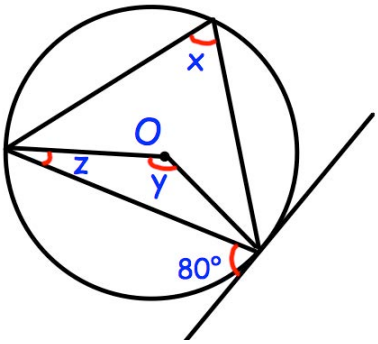

Find x, y and x

x = ……°

y = ……°

z = ……°

Geometric Proof - Videos 64, 65

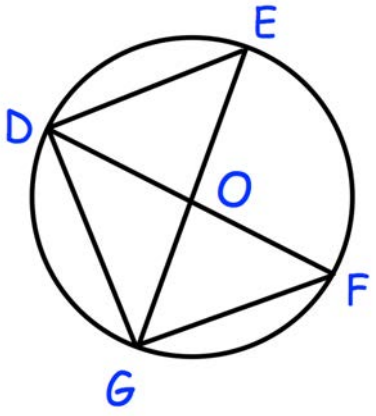

192. O is the centre of the circle.
DOF and EOG are diameters of the circle shown.
Prove triangles DEG and DFG are congruent.

Column Vectors - Video 353a

193. **a** = $\begin{pmatrix} 2 \\ 0 \end{pmatrix}$ and **b** = $\begin{pmatrix} 1 \\ 5 \end{pmatrix}$

Work out 4**a** + 2**b**

……

Vectors - Video 353

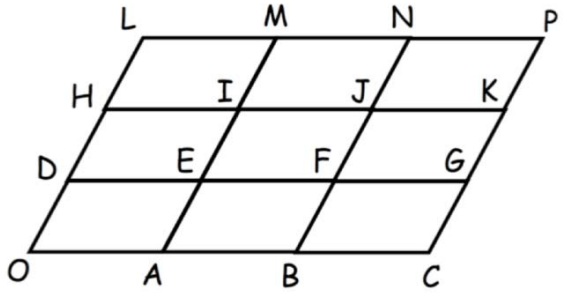

Shown below are 9 congruent parallelograms.

$\overrightarrow{OA} = \mathbf{a}$ $\overrightarrow{OD} = \mathbf{b}$

194. Write $\overrightarrow{OI}$ in terms of **a** and **b**

……

195. Show $\overrightarrow{HM}$ and $\overrightarrow{AK}$ are parallel

The line LIC is drawn.

196. Show LIC is a straight line.

Collecting Like Terms - Video 9

197. Simplify $8x + y - 5x - 5y$

……

198. Expand and simplify $2(7x - 8y) - 3(x - 4y)$

……

Substitution - Video 20

199. Given that $w = 3$ and $y = -9$

find the value of $7w - 2y$

……

200. x is an odd number
y is an even number

State if the following are odd or even

$x + y$

……

xy

……

Laws of Indices - Video 174

201. Simplify $w^{-4} \times w^{7}$

……

202. Simplify $\dfrac{w^{5}}{w^{-8}}$

……

203. Simplify $(w^{4})^{-5}$

……

Expanding Brackets - Video 13

204. Multiply out and simplify 2(x + 3) + 4(x - 1)

……

205. Expand $3y^{2}(4y - 3)$

……

Expanding 2 Brackets - Video 14

206. Expand and simplify $(x-12)(x-3)$

.....

207. Expand and simplify $(5x+4)(x-2)$

.....

Expanding 3 Brackets - Video 15

208. Expand and simplify $(x-1)(x+3)(x+5)$

.....

Factorising - Video 117

209. Factorise $4x^3+5x$

.....

Factorising Quadratics - Video 118

210. Factorise $x^2 - 6x - 55$

……

211. Factorise $x^2 - 12x + 32$

……

Factorising Harder Quadratics - Video 119

212. Factorise $3x^2 + 4x + 1$

……

213. Factorise $2x^2 + 7x - 15$

……

214. Factorise $6x^2 - 11x - 10$

……

Difference between 2 Squares - Video 120

215. Factorise $x^2 - 4$

.....

216. Factorise $81 - x^2$

.....

Letters Both Sides - Video 113

217. Solve $7x + 2 = 4x + 29$

x = ...

Forming Equations - Videos 114, 115

218.

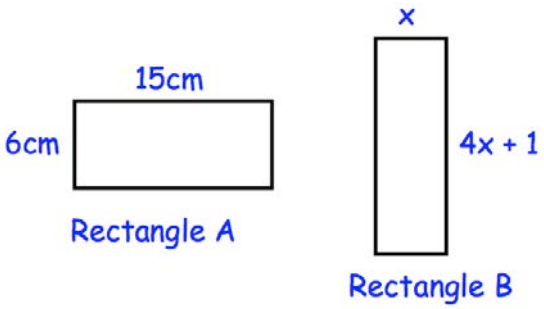

Both rectangles have the same perimeter.

Find the value of x.

.....

Solving Quadratics - Video 266

219. Solve $x^2 + 7x + 10 = 0$

……

220. Solve $x^2 - 2x - 8 = 0$

……

Quadratic Equations - Video 266

221. Solve $2x^2 + 7x - 4 = 0$

……

222. Solve $4x^2 - 4x - 35 = 0$

……

Quadratic Formula - Video 267

223. Solve $x^2 - 6x - 20 = 0$

Give your answers to 1 decimal place.

……

Forming Quadratic Equations - Video 266

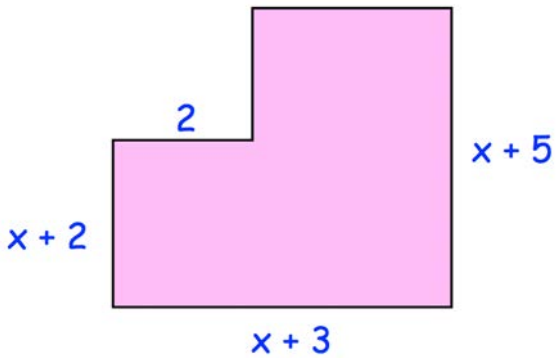

224. Writing an algebraic expression for the area of the shape

……

225. Given that the area of the shape is $74cm^2$, form an equation and solve it to find x.

x = ……

Completing the Square - Video x

226. Write $x^2 + 6x - 20$ in the form $(x + a)^2 + b$ where a and b are integers.

……

227. Use your answer to Q226 to solve $x^2 + 6x - 20 = 0$

……

Changing the Subject - Video 7

228. Make x the subject of $m = 2x - y$

x = ……

229. Make w the subject of the formula $4(g + w) = 9w - 3$

w = ……

230. Make v the subject of $s = \frac{1}{2}(u + v)t$

v = ...

Algebraic Fractions - Videos 22 to 24

231. Express $\frac{w}{3} - \frac{w+2}{4}$ as a single fraction

.....

232. Simplify fully $\frac{c-2}{4} \times \frac{12}{2c-4}$

.....

233. Simplify $\frac{x^2 + 8x}{x^2 + 10x + 16}$

.....

234. Simplify fully $\dfrac{v+3}{15} \div \dfrac{v^2+3v}{25}$

.....

Equations - Video 111

235. Solve $\dfrac{3x+5}{4} - \dfrac{x-7}{5} = 1$

.....

236. Solve $\dfrac{2x-3}{4} + \dfrac{3x+1}{5} = \dfrac{11}{5}$

.....

Harder Equations - Videos 111, 111a

237. Solve $\dfrac{3}{x-1} + \dfrac{4}{x+5} = \dfrac{1}{3}$

.....

238. Solve $\dfrac{2}{2x-1} + \dfrac{1}{x-2} = 1$

.....

Identities - Video 367

239. Work out the values of a and b in the identity

$$4(6x+5) + 4(2x+b) \equiv ax - 8$$

a = ...

b = ...

Drawing Linear Graphs - Video 186

240. (a) Complete the table of values for y = 2x + 4.

x	-1	0	1	2	3
y		4			10

(b)

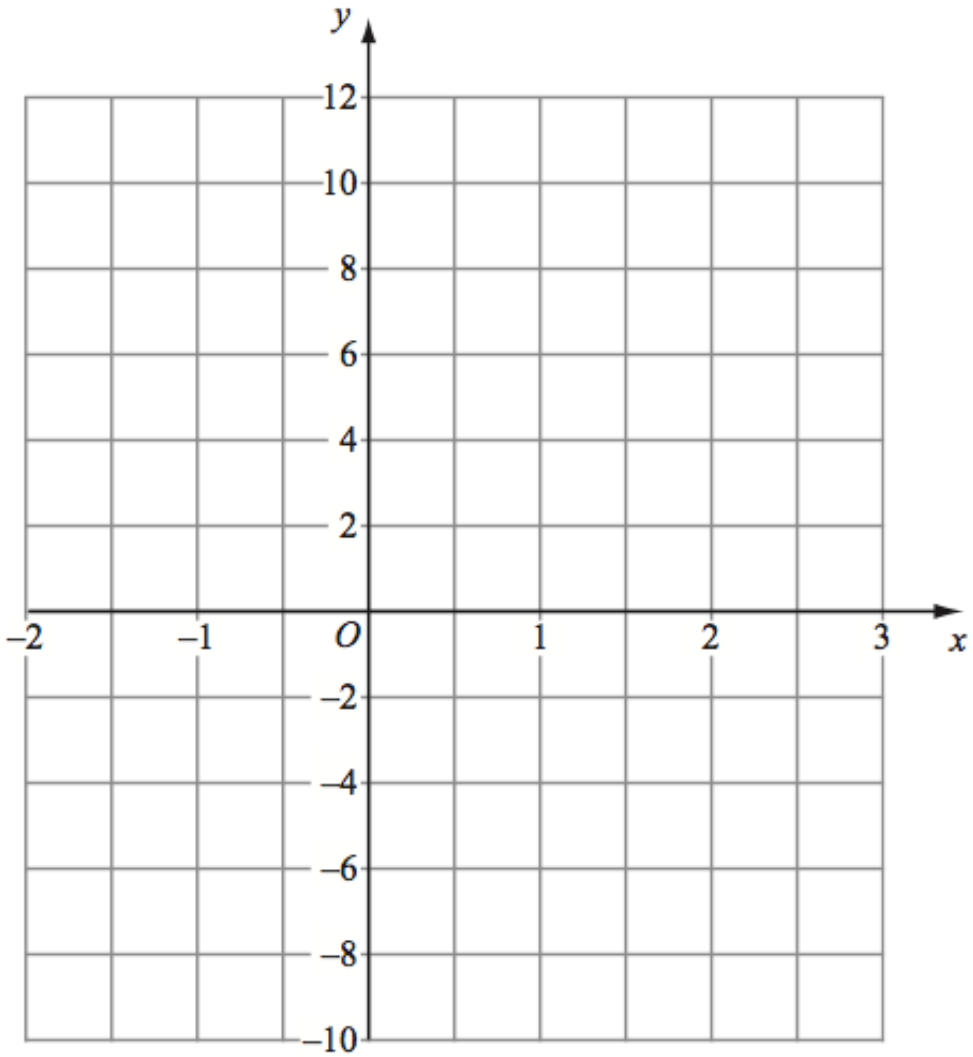

On the grid, draw the graph of y = 2x + 4 for values of x from –1 to 3.

Midpoint of a Line - Video 198

241. A(3, −2) and B(7, 10)

Find the coordinates of the midpoint of AB

……

Coordinates and Ratio - Video

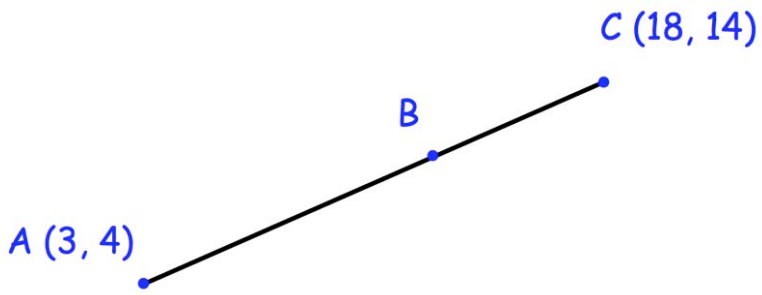

242. ABC is a straight line.
AB : BC = 3 : 2

Work out the coordinates of the point B.

……

Length of a Line - Video 263

243.

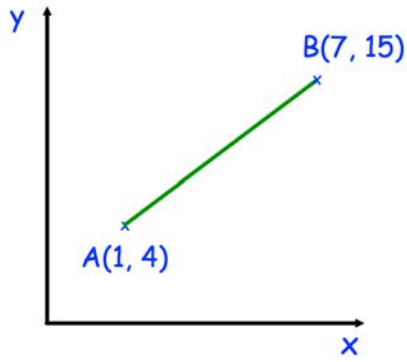

Shown below are the points A(1, 4) and B(7, 15)

Calculate the length of the line joining A and B.

……

Gradient - Video 189

244.

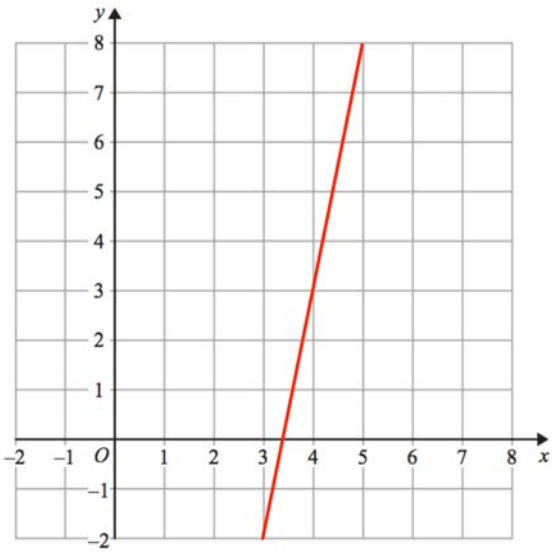

Find the gradient of the line below

……

Equation of a Line - Videos 186 to 195

245. A straight line has equation $y = 5x - 2$

(a) What is the gradient of the line?

……

(b) Write down the coordinates of the y-intercept

……

246.

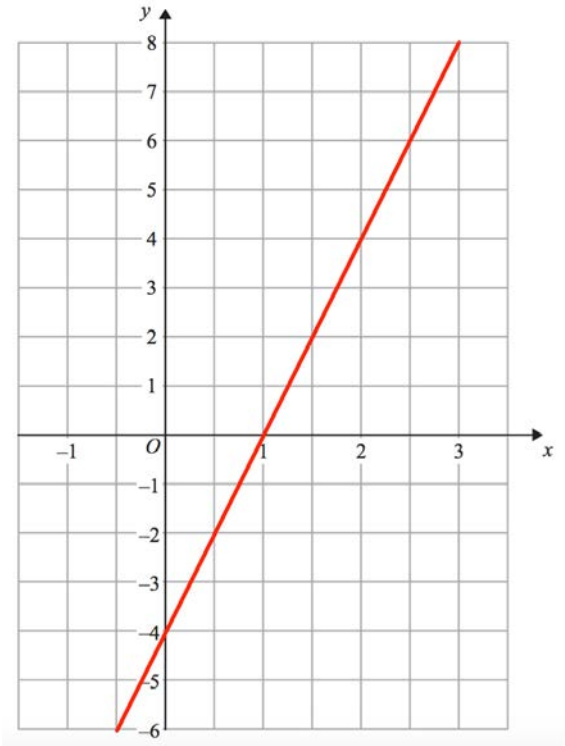

Find the equation of the line below

……

247. A straight line has a gradient of −2 and passes through the point (1, 10).

Write down the equation of the line.

……

248. Find the equation of the straight line that passes through the points (0, 3) and (4, 11)

……

249. Find the equation of the straight line that passes through the points (−8, −10) and (0, 14)

……

Parallel Lines - Video 196

250. Write down an equation of a line parallel to $y = 6x + 5$

……

251. Write down the equation of the line parallel to $y = 3x + 1$ that passes through the point (0, 2)

……

Perpendicular Lines - Video 197

252. Write down an equation of a line perpendicular to $y = 2x + 9$

……

253. Write down the equation of the line perpendicular to $y = 3x + 1$ that passes through the point (6, -5)

……

Real Life Graphs - Video 171a

254.

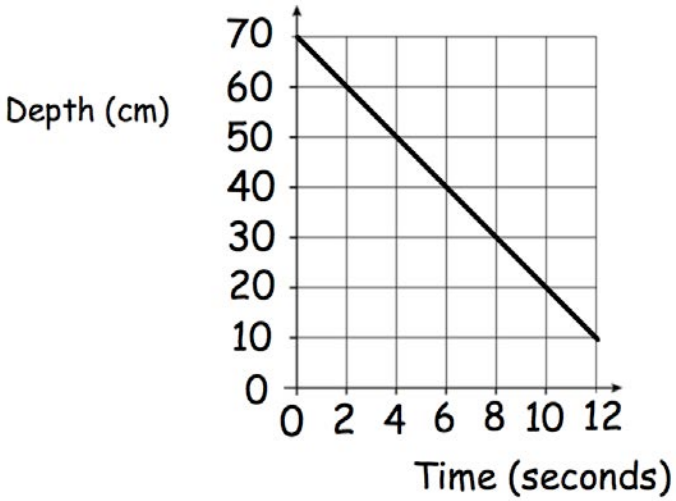

The graph below shows the depth of water in a container.

Calculate the gradient of the line

……

What does the gradient of the line represent?

……

……

Simultaneous Equations - Video 295

255. Solve the simultaneous equations

$2x + 4y = 26$
$3x - y = 4$

x = …… y = ……

256. Solve the simultaneous equations

$3x + 2y = 16$
$2x - 3y = 2$

x = …… y = ……

257. Three bananas and two pears cost 95p.
Five bananas and three pears cost £1.51

Find the cost of ten bananas and ten pears.

£……

258.

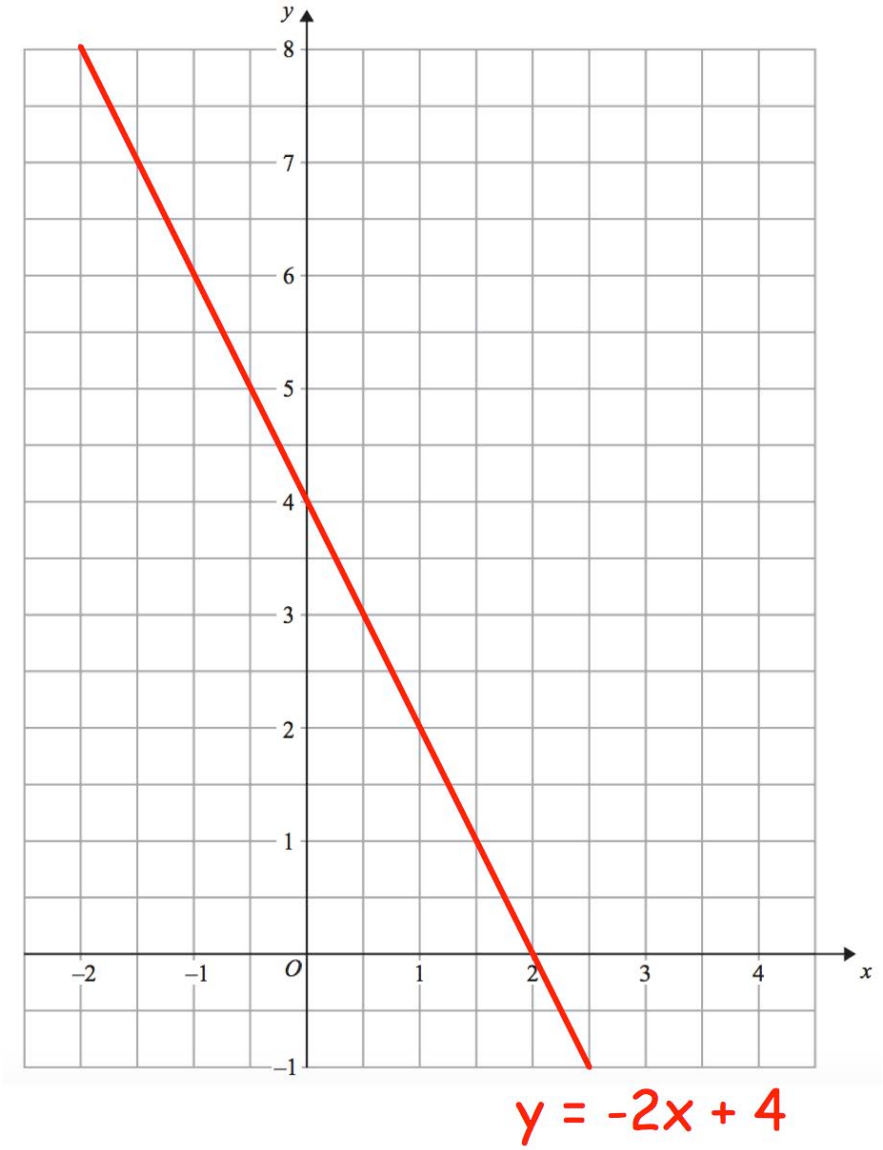

The straight line $y = -2x + 4$ has been drawn on the grid.

By drawing a suitable line, solve the simultaneous equations

$$y = -2x + 4$$

$$y = x + 1$$

x = …… y = ……

Non-Linear Simultaneous Equations - Video 298

259. Solve the equations

$$y = x + 3$$
$$y = x^2 + 5x - 2$$

……

Equation of a Circle - Video 12

The equation of a circle C, with centre O, is:

$$x^2 + y^2 = 289$$

260. Write down the coordinates of the centre of the circle, O.

……

261. Find the radius of C.

……

262. Show the point (8, 15) lies on C.

……

Equation of a Tangent - Video 372

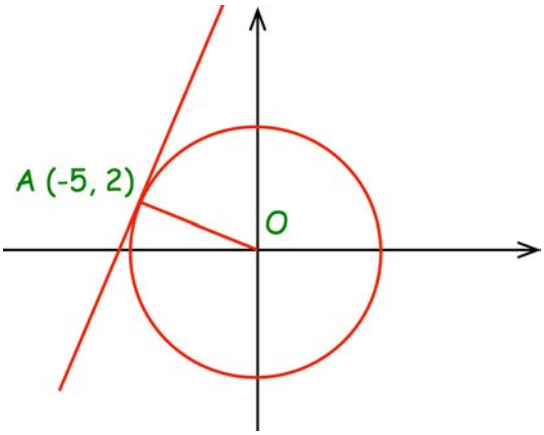

The diagram shows the circle $x^2 + y^2 = 29$ with a tangent at the point (–5, 2)

263. Find the gradient of the line AO.

……

264. Find the gradient of the tangent

……

265. Find the equation of the tangent

……

Rates of Change - Video 390a

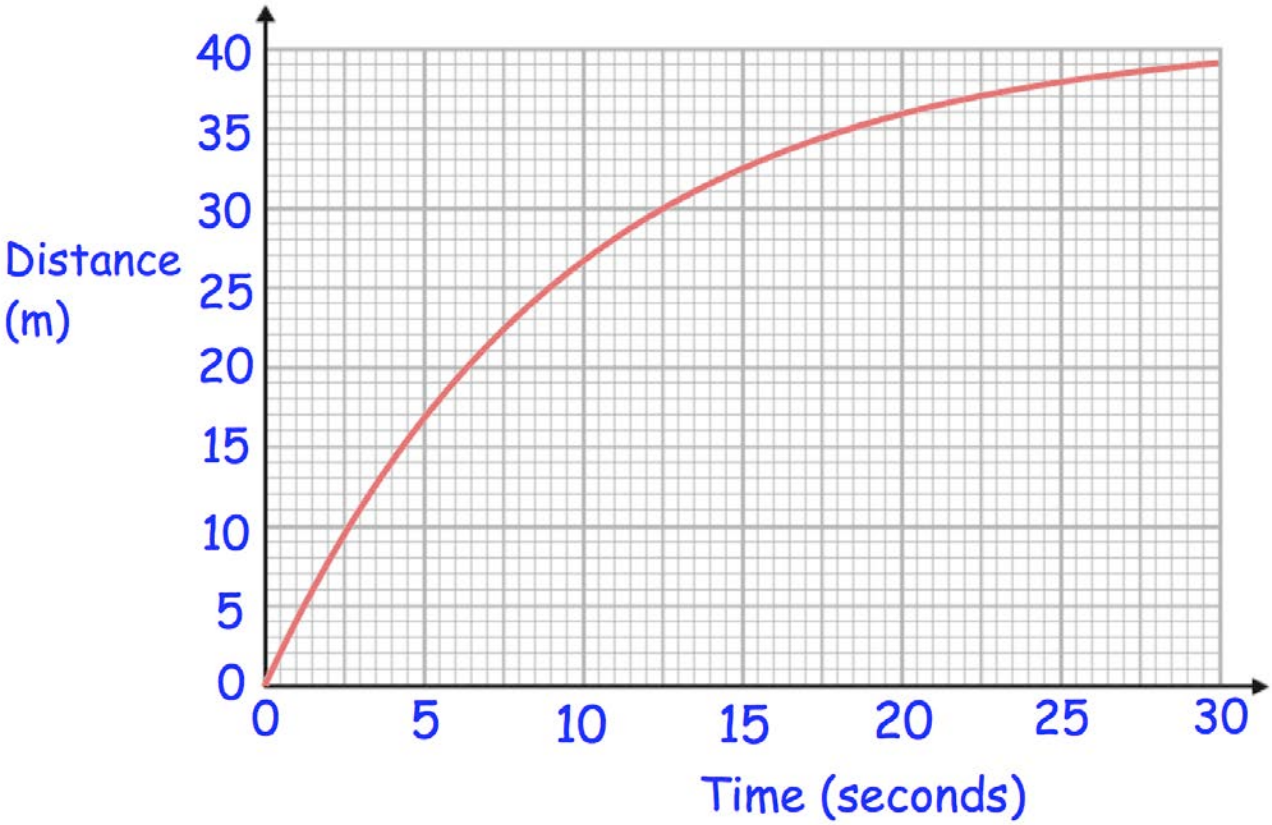

266. Work out the speed of the car when t = 5

……m/s

267. Work out the average speed of the car between t = 15 and t = 25

……m/s

Area under a Graph - Video 389

Here is a speed-time graph for a toy rocket.

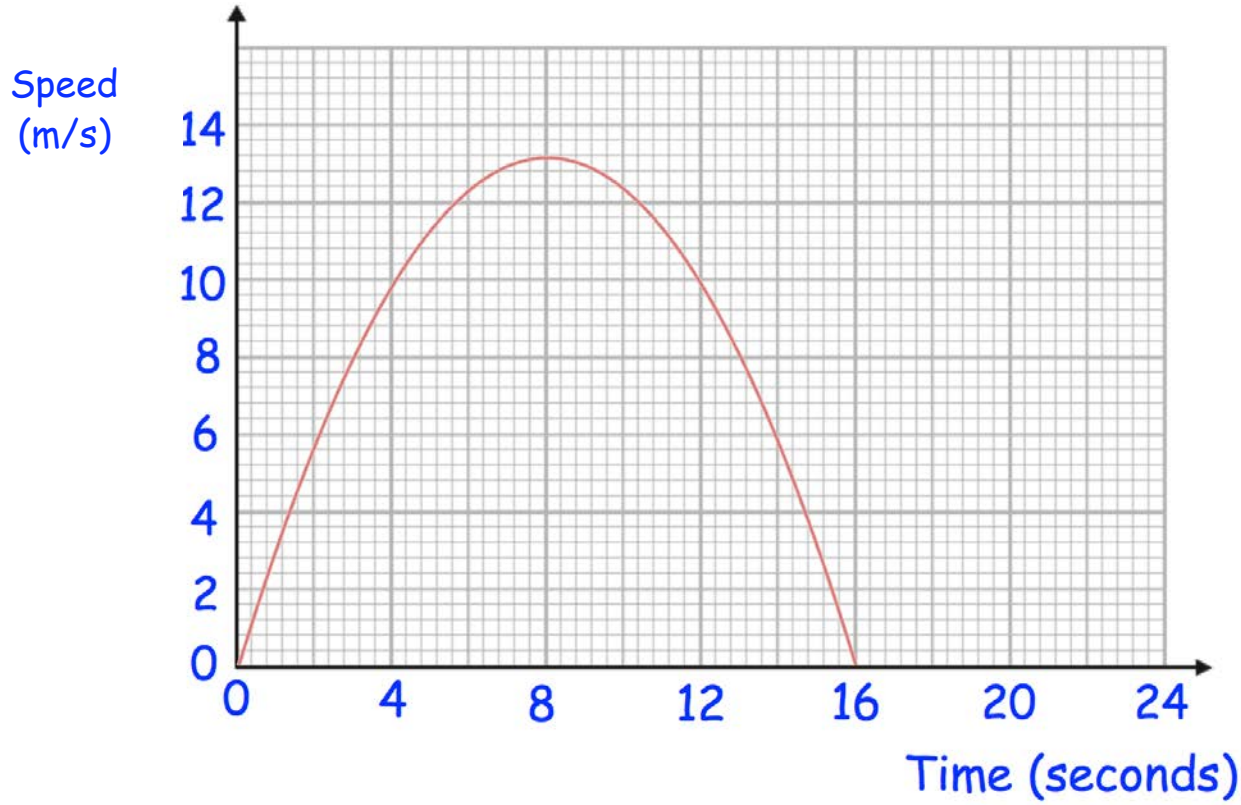

268. Work out an estimate for the distance the rocket travelled in the 16 seconds.
Use 4 strips of equal width.

……m

269. Is your answer an underestimate or an overestimate of the actual distance the rocket travelled?
Give a reason for your answer

……

……

Composite Functions - Video

f(x) = $x^2 - 3$ g(x) = $5x + 1$

270. Find fg(x)

……

271. Find gf(x)

……

272. Find gg(x)

……

273. Find ff(x)

……

Inverse Functions - Video

Given $f(x) = \dfrac{3x+4}{7}$

274. find $f^{-1}(x)$

……

275. find $f^{-1}(10)$

……

Quadratic Graphs - Video 264

276. Complete the table of values for $y = x^2 - 2x$

x	-2	-1	0	1	2	3
y		3			0	

277.

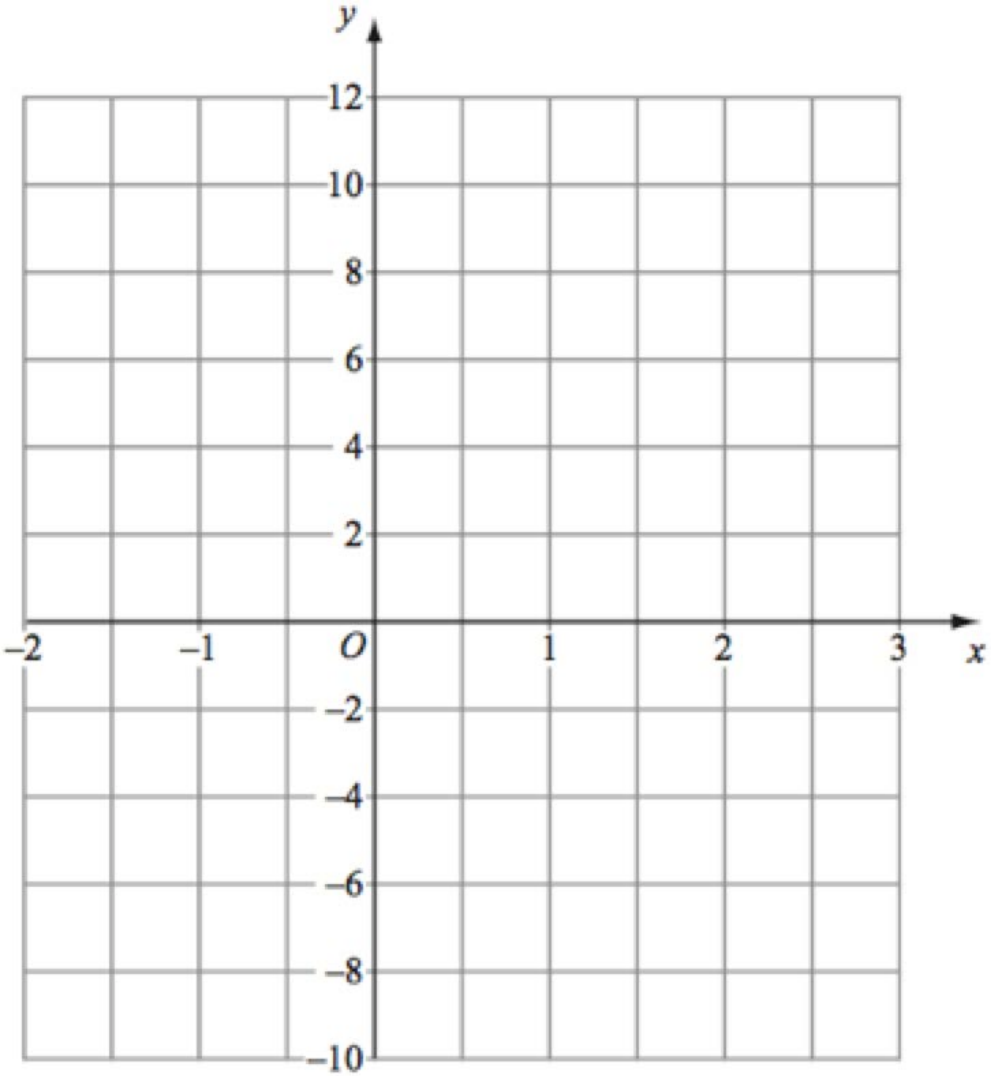

Draw the graph of $y = x^2 - 2x$

Solving Quadratics Graphically - Video 267c

278. Use the graph from the previous question to estimate the values of x when y = 2

x = ... and x = ...

Sketching Quadratics - Video 265

279.

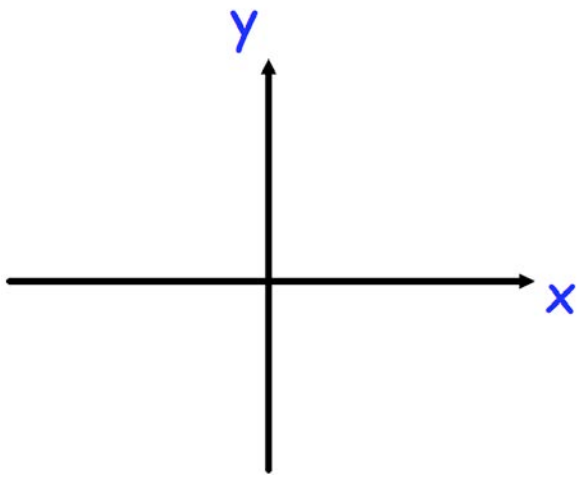

Sketch the graph of $y = x^2 - x - 12$ below.
Clearly show where the graph meets the x-axis and y-axis.

Intersection Points - Video 267c, 267d

280. Write down the coordinates of where $y = x^2 - 3x$ and y = x intersect.

.....

Quadratics - Graphical Solutions - Video 267d

281.

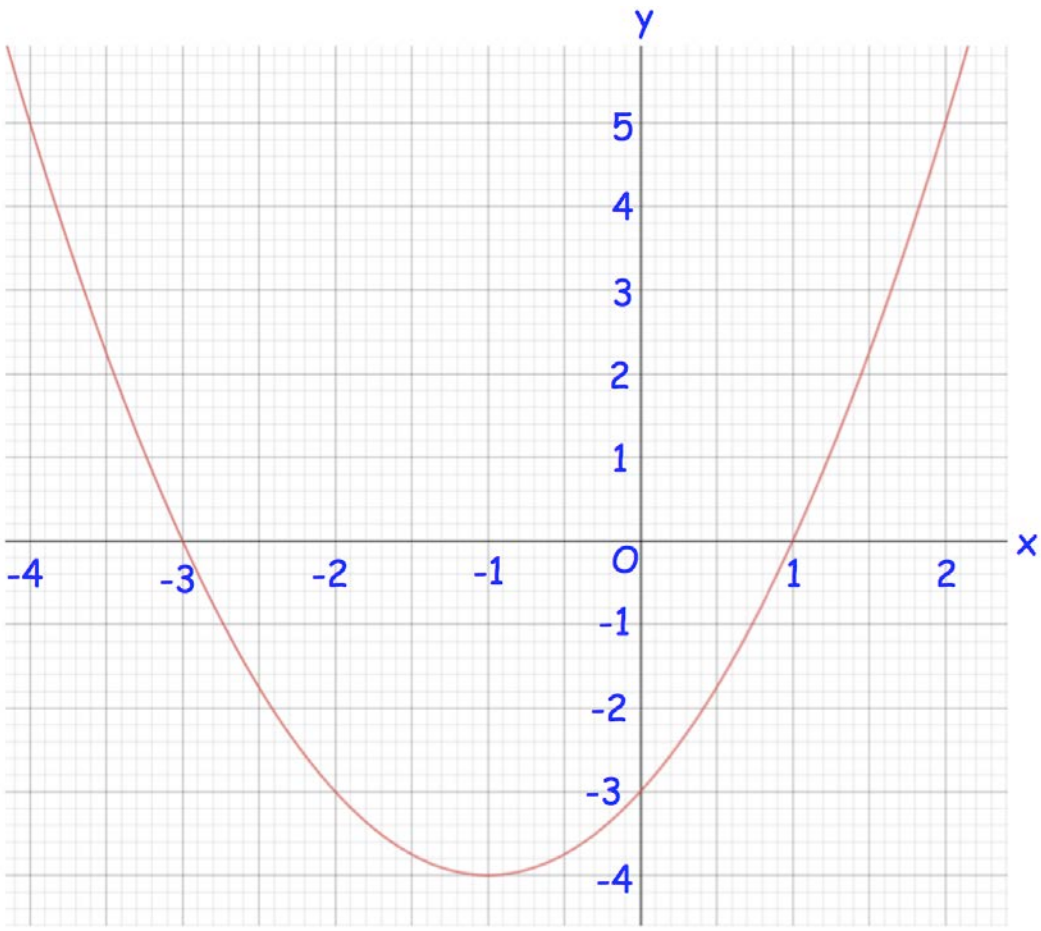

Shown below is the graph of $y = x^2 + 2x - 3$

By drawing an appropriate straight line, use your graph to find estimates for solutions of $x^2 + 3x - 2 = 0$

……

Quadratic Graphs - Turning Points and Symmetry - Video

282. Find the coordinates of the turning point of the graph $y = x^2 + 8x - 17$

……

283. Find the equation of the line of symmetry of $y = x^2 + 8x - 17$

……

Reciprocal Graphs - Video 346

284. Complete the table of values for $y = \frac{5}{x}$

x	0.5	1	2	4	8	10
y						

285.

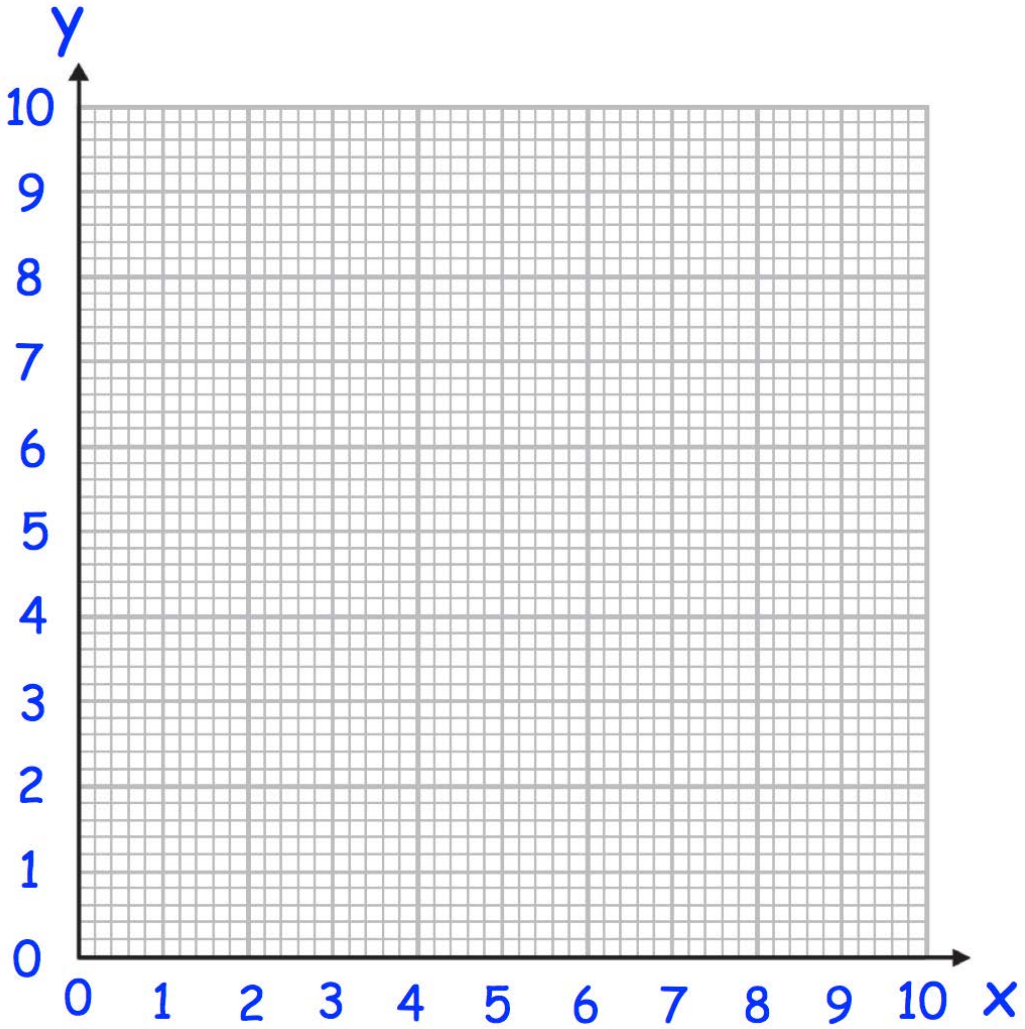

On the grid, draw the graph of $y = \frac{5}{x}$ for $0.5 \leq x \leq 10$

Cubic Graphs - Video 344

286. Complete the table of values for $y = x^3 - 2x + 3$

x	-2	-1	0	1	2
y					

287.

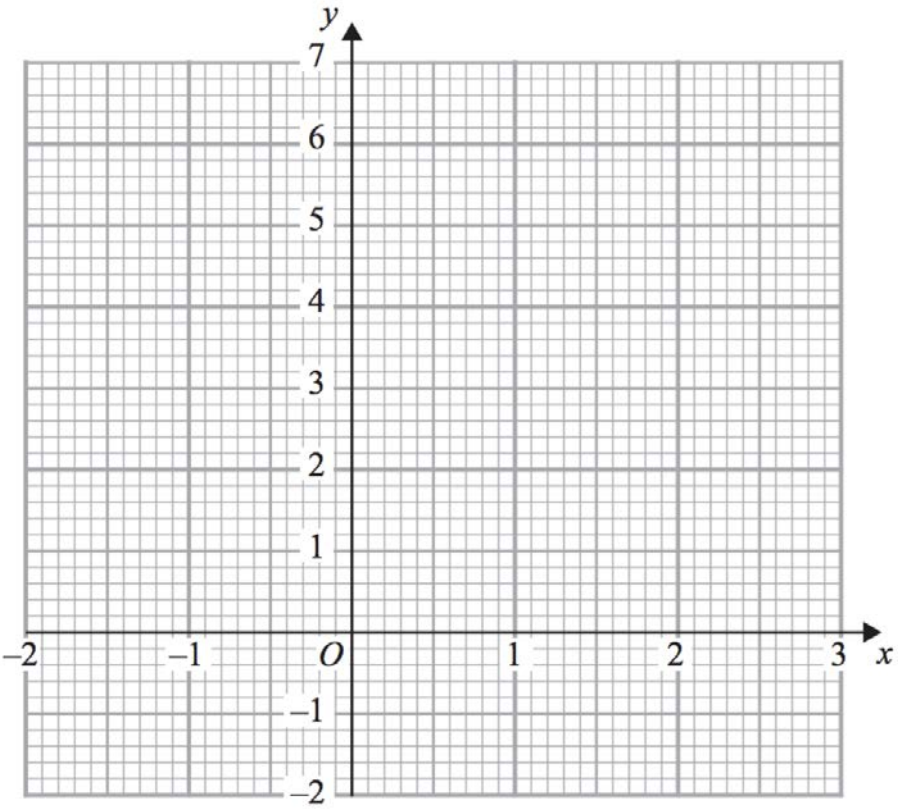

On the grid, draw the graph of $y = x^3 - 2x + 3$ for $-2 \leq x \leq 2$

Exponential Graphs - Video 345

288.

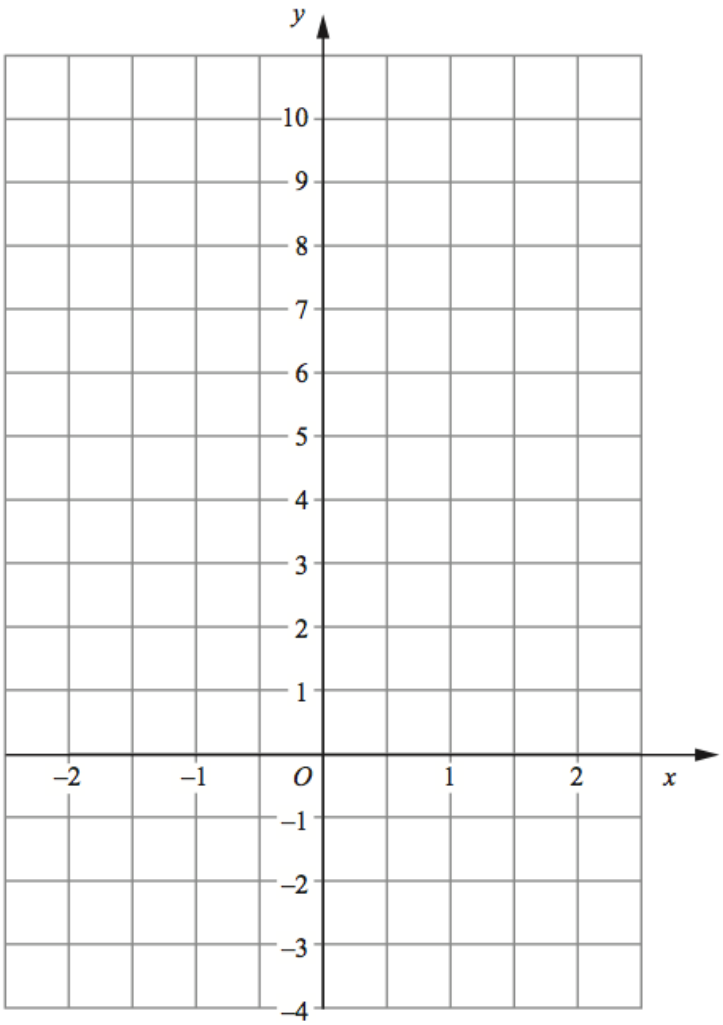

Draw $y = 3^x$ for values from -2 to 2

Transforming Graphs - Video 345

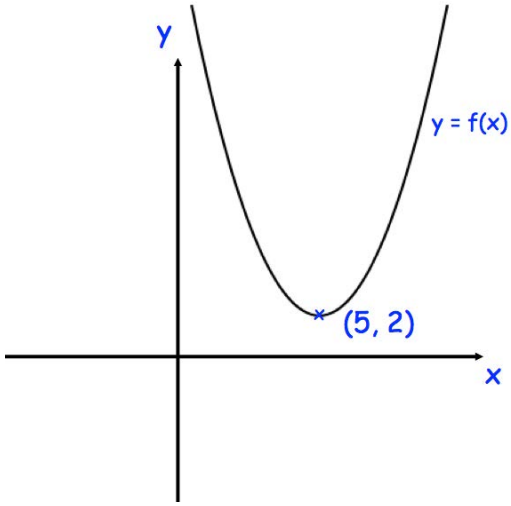

Shown below is the graph of y = f(x)
The coordinates of the minimum point are (5, 2).

Write down the coordinates of the minimum point of the curve with equation.

289. y = f(x) - 1

……

290. y = f(-x)

……

291. y = f(x + 1)

……

292. y = -f(x)

……

Iteration - Video

293. Use the iteration formula $x_{n+1} = \sqrt[3]{5 - \frac{1}{x_n}}$ three times with $x_0 = 1.5$ to

find an estimate for the solution of $x^4 - 5x + 1 = 0$

.....

294. $T_{n+1} = 1.2T_n + 800$

In their first season, an ice hockey team sold 1000 season tickets.

Work out how many season tickets were sold in their fourth season.

.....

Trig Graphs - Video

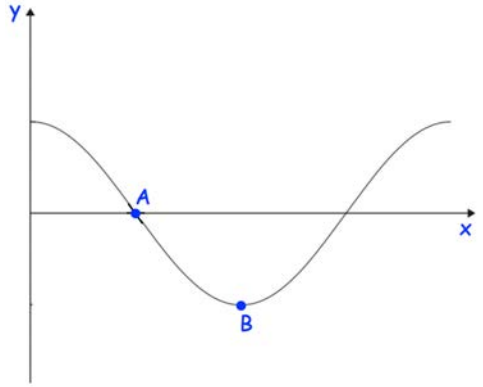

Here is a sketch of $y = cos(x)$ for $0^\circ \leq x \leq 360^\circ$

295. Write down the coordinates of the point A.

.....

296. Write down the coordinates of the point B.

.....

Solving Inequalities - Video 178

297. Solve $4x < 32$

.....

298. Solve $5x + 1 > 91$

.....

299. Solve $7x - 5 \leq 3x + 11$

.....

Inequalities (number line) - Video 177

300.

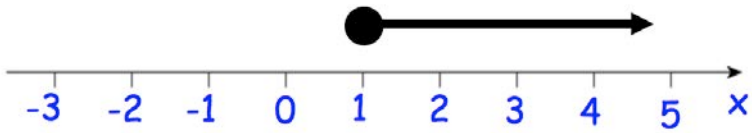

Write down the inequality shown above.

……

301.

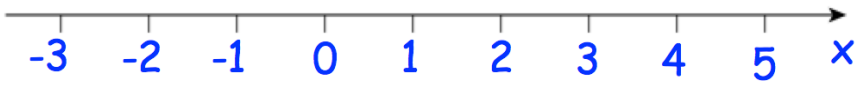

Solve the inequality $2x - 1 < 5$ and represent the answer on the number line below.

302. List all the integers that satisfy the inequality $4 < 3n < 15$

……

Graphical Inequalities - Video 182

303.

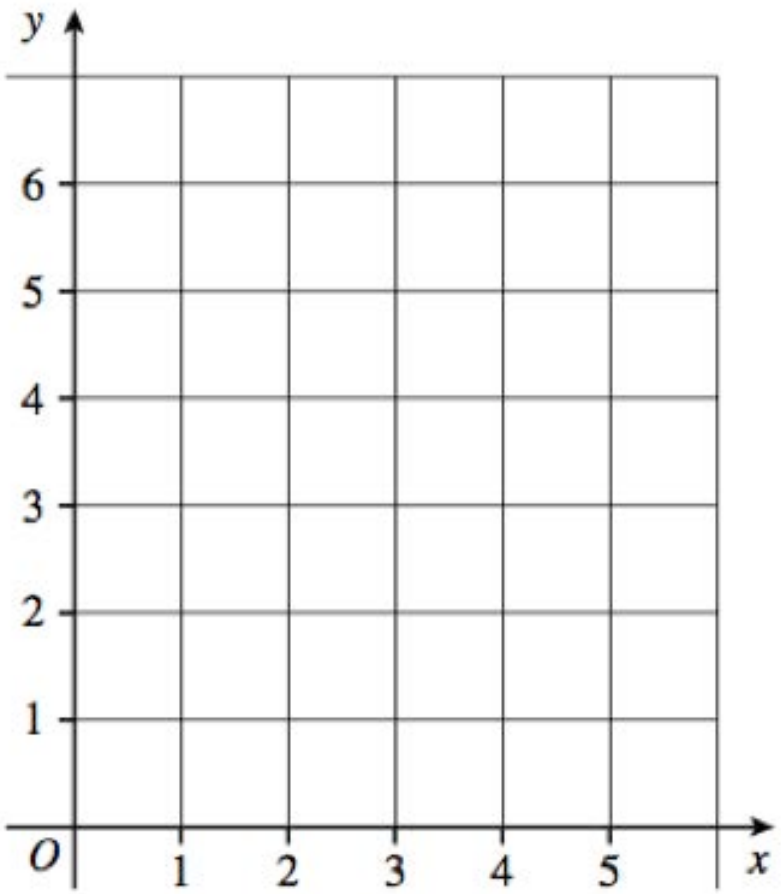

On the grid, clearly indicate the region that satisfies all these inequalities.

$x \geq 3$ $\quad$ $y \geq 1$ $\quad$ $x + y \leq 5$

304. Solve the inequality $x^2 - x - 30 < 0$

……

305. Solve the inequality $x^2 - 8x + 12 \geq 0$

……

306. Solve the inequality $7x^2 + 8x + 1 > 0$

……

Triangular Numbers - Video 229

307. List the first 6 triangular numbers

……

Fibonacci - Video 287a

308. Here are the first five terms of a Fibonacci sequence.

2 5 7 12 19

Write down the next two terms of the sequence.

…… and ……

nth Term - Video 288

309. Find the nth term of 9, 20, 31, 42 … …

……

310. Find the nth term of 50, 48, 46, 44 … …

……

311. Find the nth term and the 100th term of 7, 10, 13, 16 … …

nth term = ……

100th term = ……

Arithmetic Progressions - Video 375

312. The first two terms of an arithmetic progression are 3y and 7y.

Find the fifth term of the progression.

……

Geometric Progressions - Video 375

313. Circle the geometric progression.

11, 9, 7, 5 … 1, 4, 9, 16 … 11, 21, 31, 41 … 1, 4, 16, 64 …

314. The third term of a geometric sequence is 48
The fourth term of a geometric sequence is 24

Work out the difference between the first and fifth terms.

……

Quadratic nth Term - Video 388

315. Find the nth term of 7, 11, 17, 25 …

……

Algebraic Proof - Video 365

316. Prove $(n+2)^2 - (n-2)^2 + 3$ is always odd for all positive integer values of n.

……

Frequency Trees - Video 376

317.

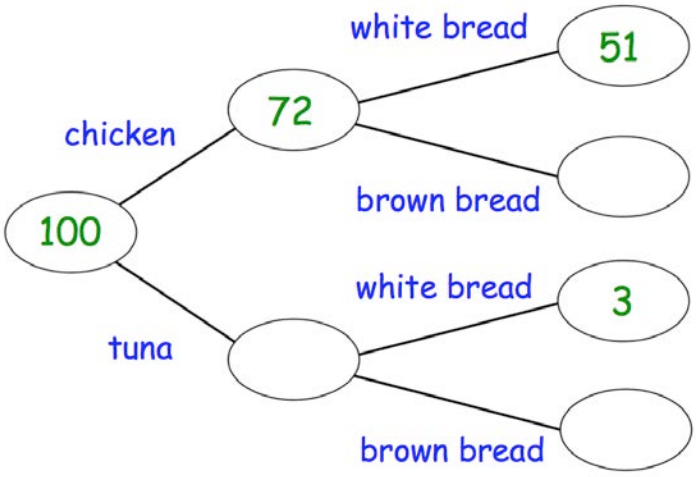

Complete the frequency tree.

Two-way Tables - Video 319

318. Complete the two-way table.

	T-shirts	Jumpers	Coats	Total
Small	2	36	28	
Medium		0	1	10
Large		51		
Total			44	200

Composite Bar Charts - Video 148b

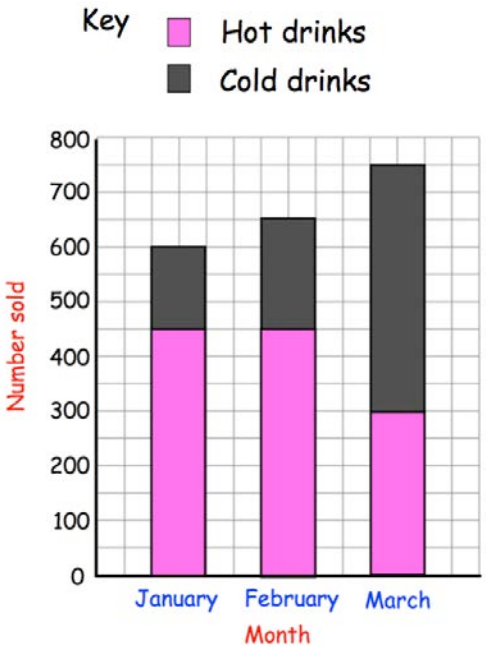

319. How many cold drinks were sold in total over 3 months?

……

Pie Charts - Videos 163, 164

320.

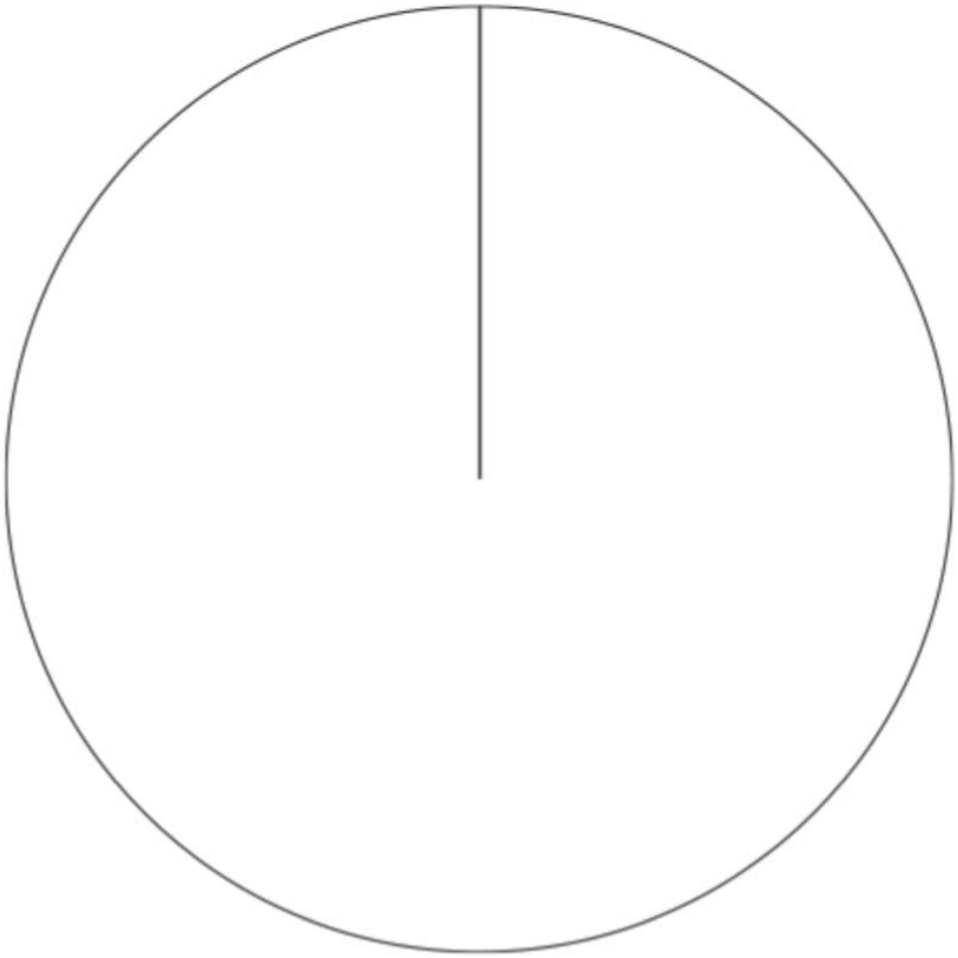

Sixty beads are placed in a box.
Draw a pie chart to represent the colours of the beads in the box.

Colour	Frequency
Blue	25
Green	14
Red	21

Scatter Graphs - Videos 165 to 168

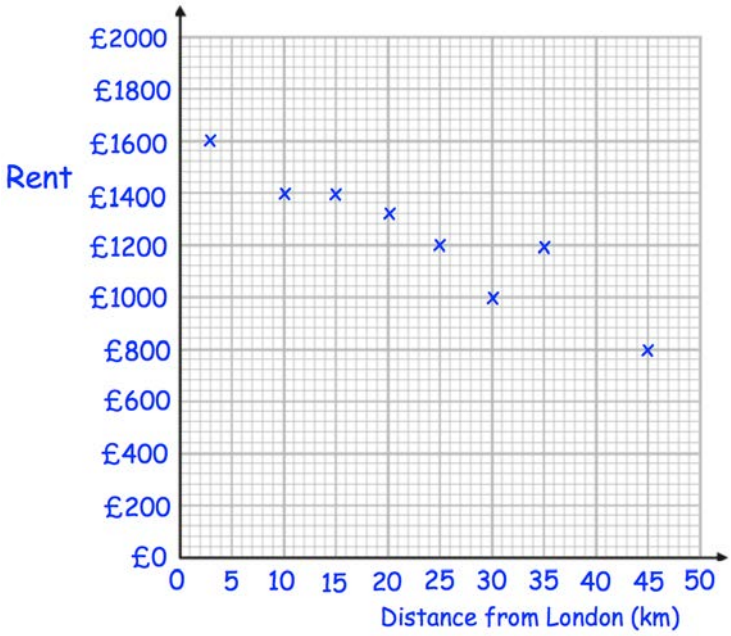

The scatter graph shows information about the cost of renting apartments and their distance from London.

321. What type of correlation is shown?

……

322. Estimate the cost of renting an apartment 40km from London.

£……

323. Explain why it may not be sensible to use the scatter graph to estimate the cost of renting an apartment that is 75km from London.

……

……

Frequency Polygons - Videos 155, 156

324.

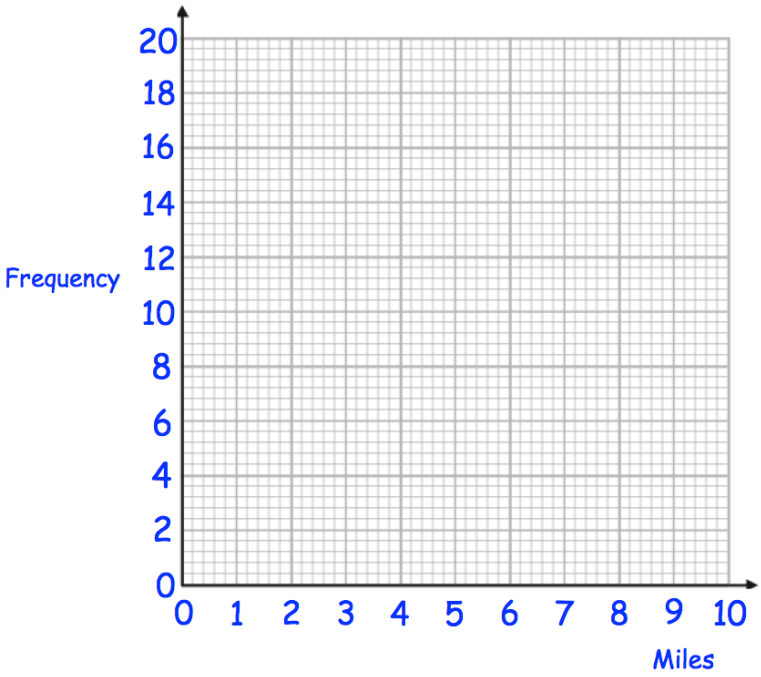

Draw a frequency polygon to represent the data in the table.

Distance (miles)	Frequency
$0 < d \leq 2$	20
$2 < d \leq 4$	10
$4 < d \leq 6$	11
$6 < d \leq 8$	4
$8 < d \leq 10$	3

Mode from a Frequency Table - Video 56a

325. The table shows the number of apples eaten one day by 40 people.

Number of apples	Frequency
0	11
1	14
2	8
3	7

Write down the modal number of apples eaten.

.....

Mean from a Frequency Table - Video 54

326. The table shows the number of apples eaten one day by 10 people.

Number of apples	Frequency
0	2
1	2
2	5
3	1

Work out the mean number of apples eaten.

……

Median from a Frequency Table - Video 51

327. The table shows the number of apples eaten one day by 9 people.

Number of apples	Frequency
0	3
1	4
2	1
3	1

Work out the median number of apples eaten.

……

Combined Mean - Video 53a

328. There are 40 houses in Greenvale and 60 houses in Redville.

The mean number of cars per house in Greenvale is 1.5
The mean number of cars per house in Redville is 3

Work out the mean number of cars per house in both villages.

……

Estimated Mean - Video 55

329. Work out an estimate for the mean length.

Length (cm)	Frequency
$0 \leq L < 30$	8
$30 \leq L < 60$	43
$60 \leq L < 90$	25
$90 \leq L < 120$	4

……

Modal Class - Video 56a

330. Write down the modal class interval.

Length (cm)	Frequency
$0 \leq L < 30$	8
$30 \leq L < 60$	43
$60 \leq L < 90$	25
$90 \leq L < 120$	4

……

Class containing Median - Video 52a

331. Which class interval contains the median?

Length (cm)	Frequency
$0 \leq L < 30$	8
$30 \leq L < 60$	43
$60 \leq L < 90$	25
$90 \leq L < 120$	4

……

Median from Grouped Data - Video 52

332. Work out an estimate of the median length.

Length (cm)	Frequency
$0 \le L < 30$	8
$30 \le L < 60$	43
$60 \le L < 90$	25
$90 \le L < 120$	4

……

Stem-and-Leaf - Videos 169, 170

333. The stem and leaf diagram shows the heights of 14 friends visiting a theme park

Key: 13|5 means 135cm

13	5	7	8			
14	1	1	2	6	7	9
15	0	2	7			
16	1	8				

What fraction of the friends have a height greater than 1.4m?

……

Quartiles - Video 57b

Here are the ages of 11 people.

20 24 29 30 36 37 41 42 50 55 56

334. Find the lower quartile

……

335. Find the upper quartile

……

336. Find the interquartile range

……

Cumulative Frequency - Videos 153, 154

The table below shows the ages of 100 employees.

Age, x years	Frequency
$20 < x \leq 30$	12
$30 < x \leq 40$	30
$40 < x \leq 50$	28
$50 < x \leq 60$	22
$60 < x \leq 70$	8

337. Complete the cumulative frequency table.

Age, x years	Cumulative Frequency
$20 < x \leq 30$	
$20 < x \leq 40$	
$20 < x \leq 50$	
$20 < x \leq 60$	
$20 < x \leq 70$	

338.

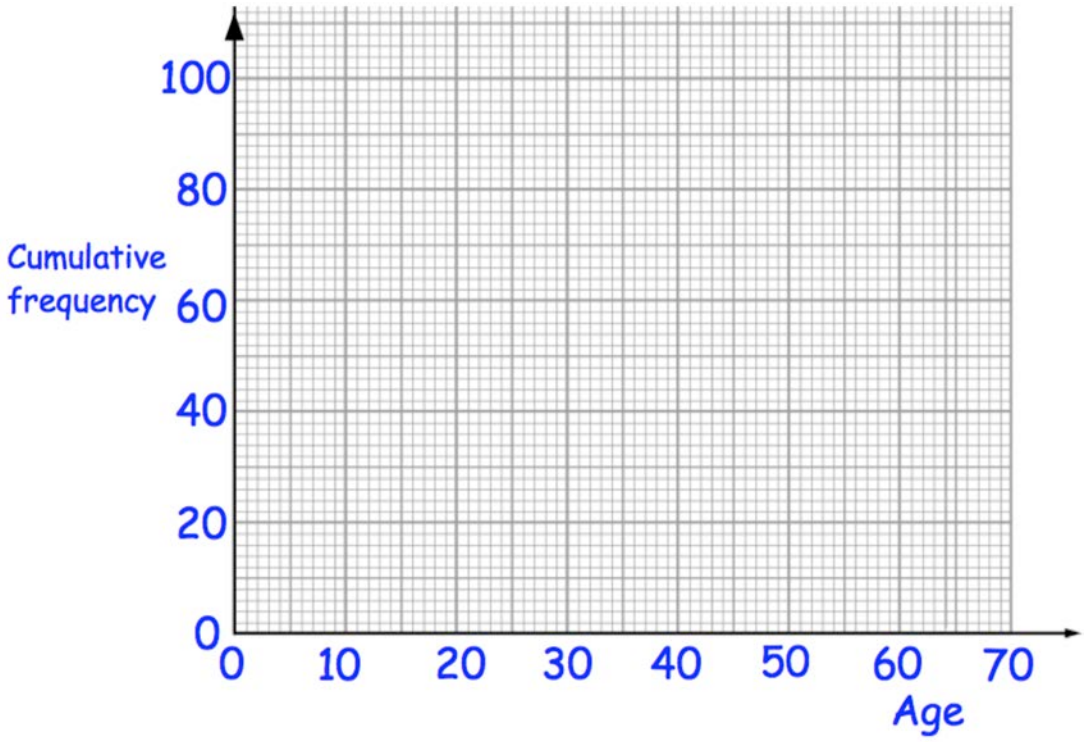

Draw a cumulative frequency curve.

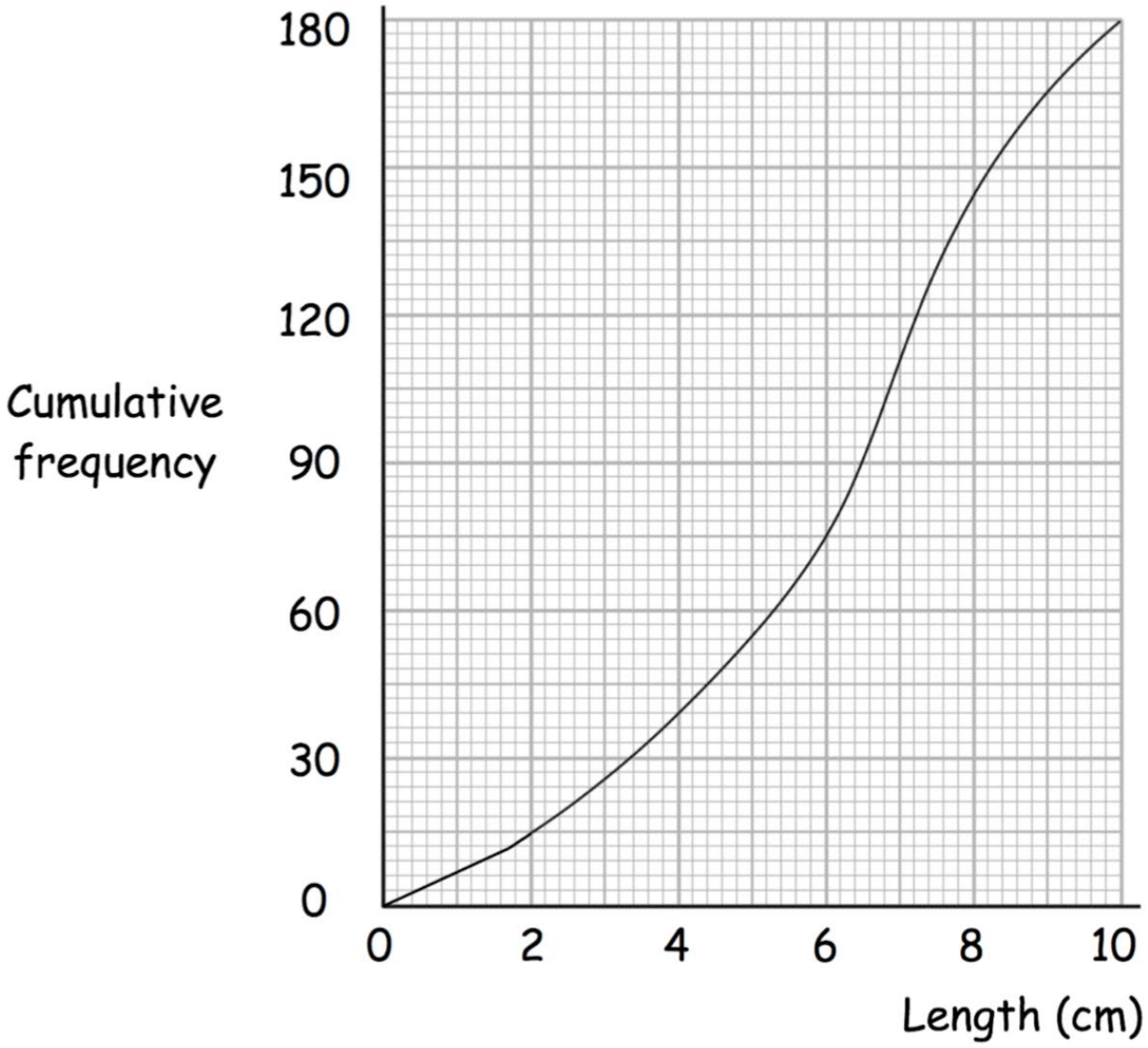

180 students were asked to draw a 6cm line.
The cumulative frequency curve shows the actual lengths of their lines.

339. Find an estimate of the median

……cm

340. Find an estimate of the lower quartile

……cm

341. Find the interquartile range

……cm

342. Estimate how many people drew a line shorter than 2cm

……

343. Estimate how many people drew a line longer than 9cm

……

344. 20% of people drew a line shorter than x cm
Find an estimate for x.

……cm

Box Plots - Videos 149, 150

345.

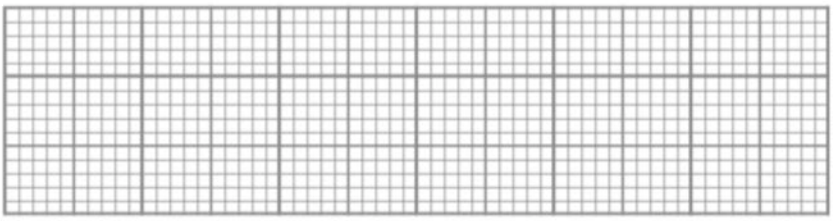

Draw a box plot to show this information

Lowest Value	7
Median	35
Upper Quartile	41
Range	45
Interquartile Range	11

Histograms - Videos 157 to 159, 52

The table below shows the waiting times of 40 patients in a hospital.

Waiting time, h	Frequency
$0 < h \leq 0.5$	8
$0.5 < h \leq 1$	10
$1 < h \leq 1.5$	7
$1.5 < h \leq 3$	9
$3 < h \leq 5$	6

346.

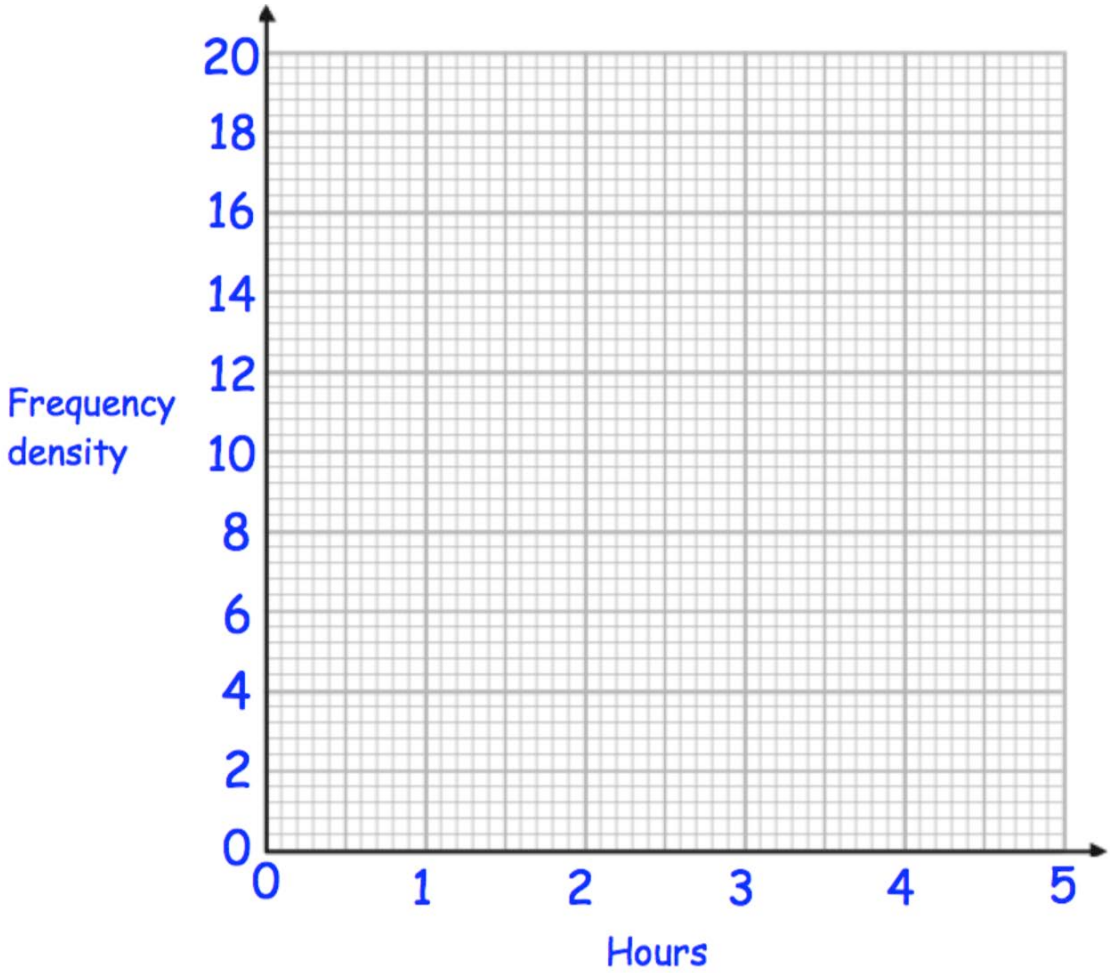

Draw a histogram to represent this information.

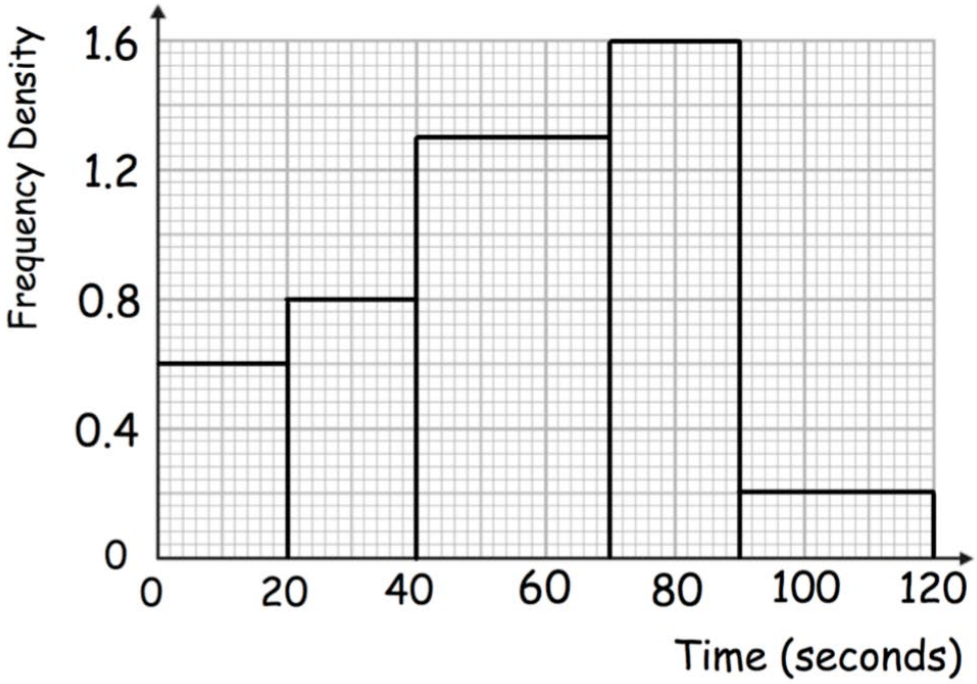

The histogram shows information about the time taken to answer a question by a group of students.

12 students answered the question in less than 20 seconds.

347. How many students took between 70 and 90 seconds?

……

348. Estimate how many students took longer than 100 seconds.

……

349. What fraction of the students took longer than 40 seconds to answer?

……

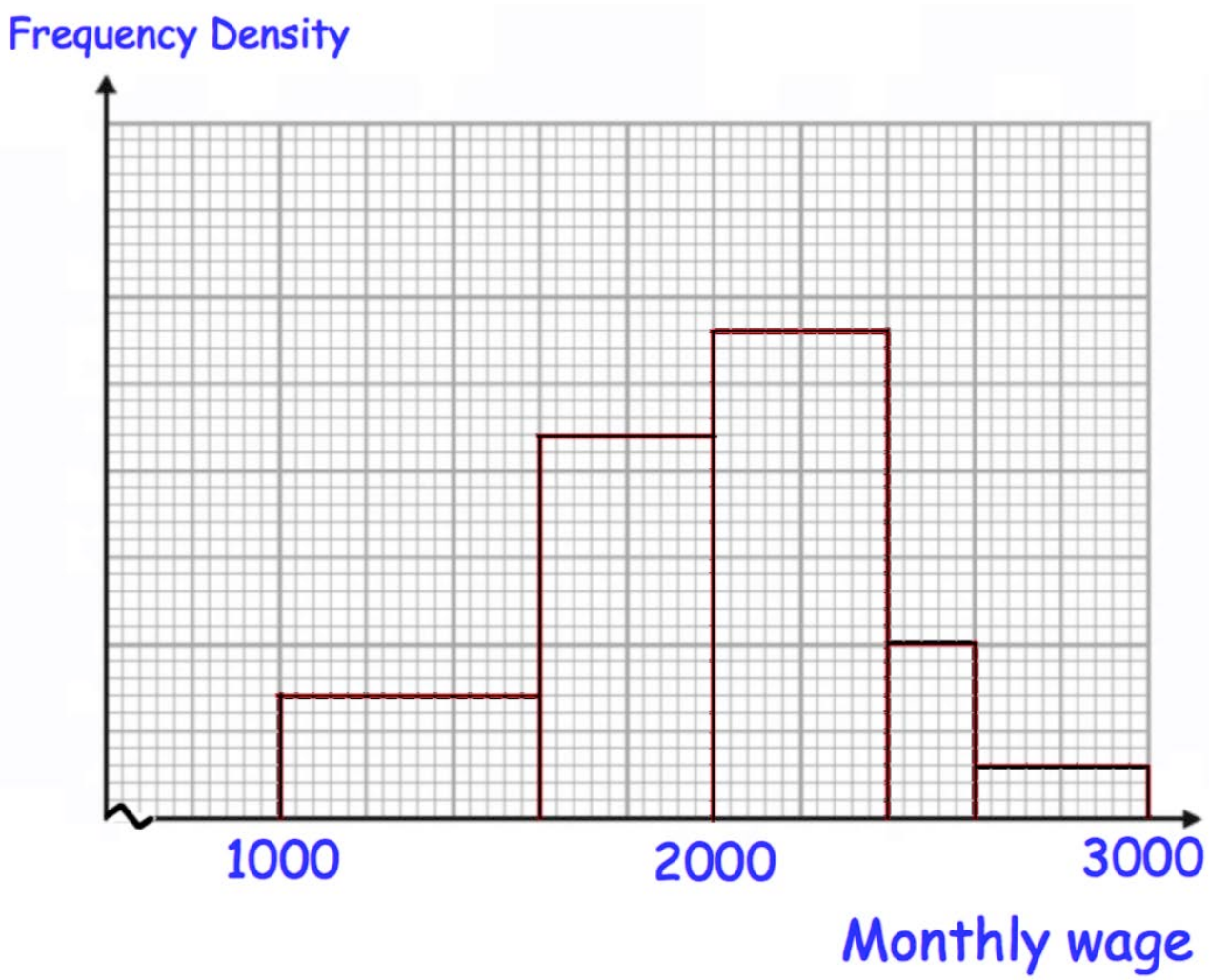

The histogram below shows the monthly salaries of employees.
There are 216 people who have a monthly salary of between £1800 and £2100.

350. Work out an estimate of how many employees have a salary of between £2300 and £2900

……

Probability - Video 245

351. There are white, orange, purple and pink beads in a box.

The table shows the probability of selecting a white and an orange bead.
The probability of a purple : probability of a pink = 2 : 5

Complete the table.

Colour	White	Orange	Purple	Pink
Probability	0.29	0.15		

Not Happening - Video 250

352. On a day in December, the probability of it snowing is 0.315

What is the probability of it **not** snowing?

……

Expectation - Video 248a

353. The probability that a machine makes a faulty lightbulb is 0.008

Last week the machine made 4500 lightbulbs.

Work out how many lightbulbs should be faulty.

……

Relative Frequency - Video 248

David and Becky want to estimate how many yellow jelly beans are in a tub.

A trial consists of taking a jelly bean at random, noting the colour, and replacing the jelly bean in the tub.

	Number of trials	Number of yellow jelly beans chosen
David	20	3
Becky	100	11

354. Write down the relative frequency of David taking a yellow jelly bean.

……

355. Write down the relative frequency of Becky taking a yellow jelly bean.

……

356. Whose experiment gives the more reliable results?
Give a reason for your answer.

……

……

Tree Diagrams - Video 252

Siobhan has 10 socks in a drawer.
6 socks are black and 4 socks are white.
She picks a sock at random, puts it back and then takes out a second at random.

357.

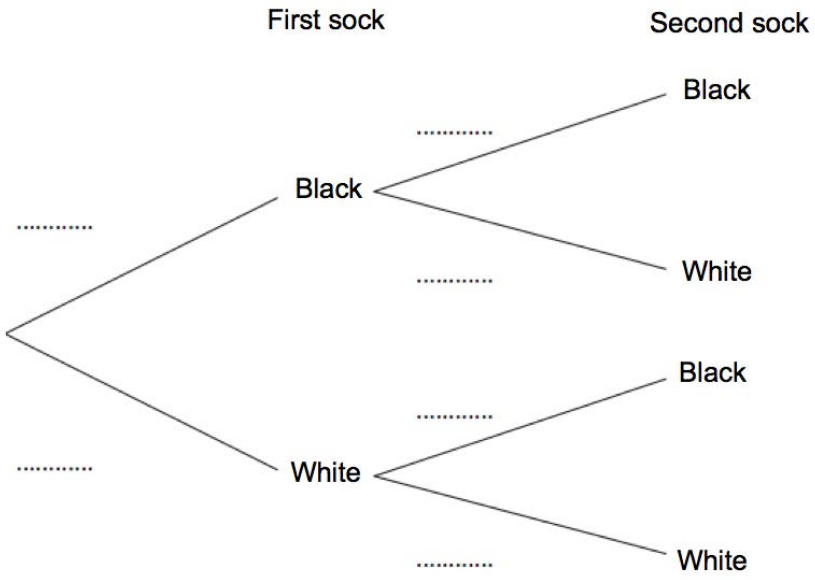

Complete the tree diagram.

358. Work out the probability that the two socks are both white.

.....

359. Work out the probability that the two socks are the same colour.

.....

360. Work out the probability that the two socks are different colours.

.....

Independent Events - Video 249

361. Jackson and Kelvin each sit a test.

The probability that Jackson passes is 0.8
The probability that Kelvin passes is 0.6

Find the probability that both of them pass.

……

Conditional Probability - Video 247

Dexter has 7 red and 5 green socks in a bag.
He takes out two socks at random from the bag, without replacement.

362. Find the probability that the two socks are the same colour.

……

363. Find the probability that the two socks are different colours.

……

Venn Diagrams - Video 380

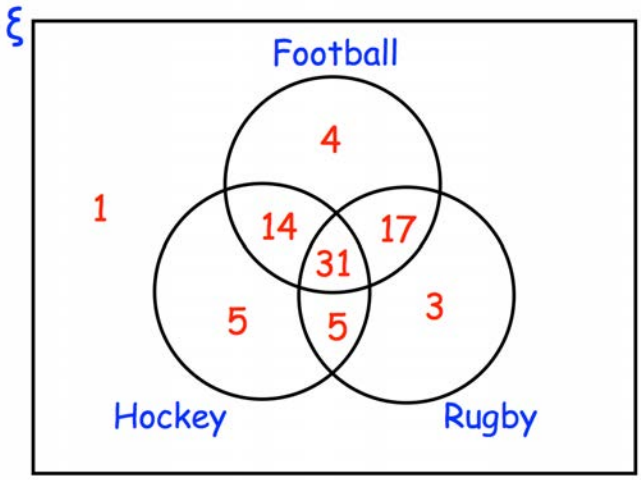

Jennifer asked 80 people which sports they enjoy from football, hockey and rugby.

364. How many people enjoy all three sports?

……

365. How many people enjoy football and rugby but not hockey?

……

366.

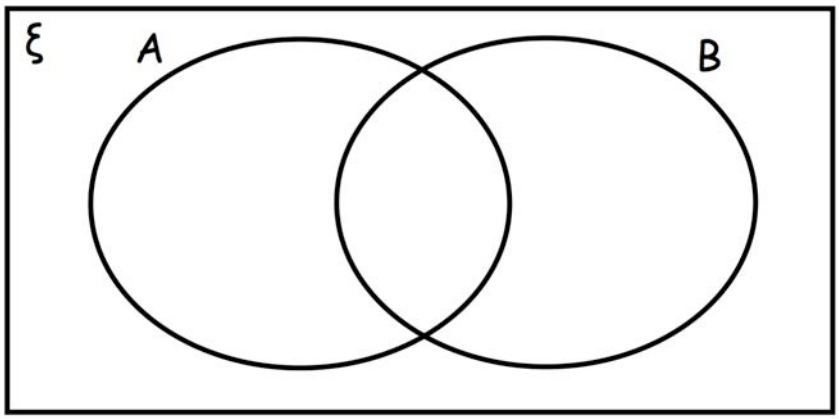

$\xi = \{1, 2, 3, 4, 5, 6, 7, 8, 9\}$

$A = \{1, 5, 7, 9\}$
$B = \{3, 7, 9\}$

Complete the Venn diagram

A number is chosen at random, find the probability of:

367. $P(A')$

……

368. $P(A \cup B)$

……

369. $P(A \cap B)$

……

Samples - Video 281a

Mrs Martin wants to open a new restaurant in her town.
She wants to find out what type of food people in her town like.

370. Caolán suggests that she posts a survey to 100 people chosen at random across the country.

Explain why this is not sensible.

……

……

371. Jack suggests that she surveys 5 people in the town centre.

Explain how Jack's suggestion could be improved.

……

……

Capture Recapture - Video 391

Kathryn wants to estimate how many fish live in a pond.

On Monday, she captures and tags 60 fish.
She then releases them back into the pond.

On Wednesday, Kathryn captures 40 fish.
6 of the fish are tagged.

372. Estimate how many fish live in the pond.

……